Form II Home Learning 27/03/2020

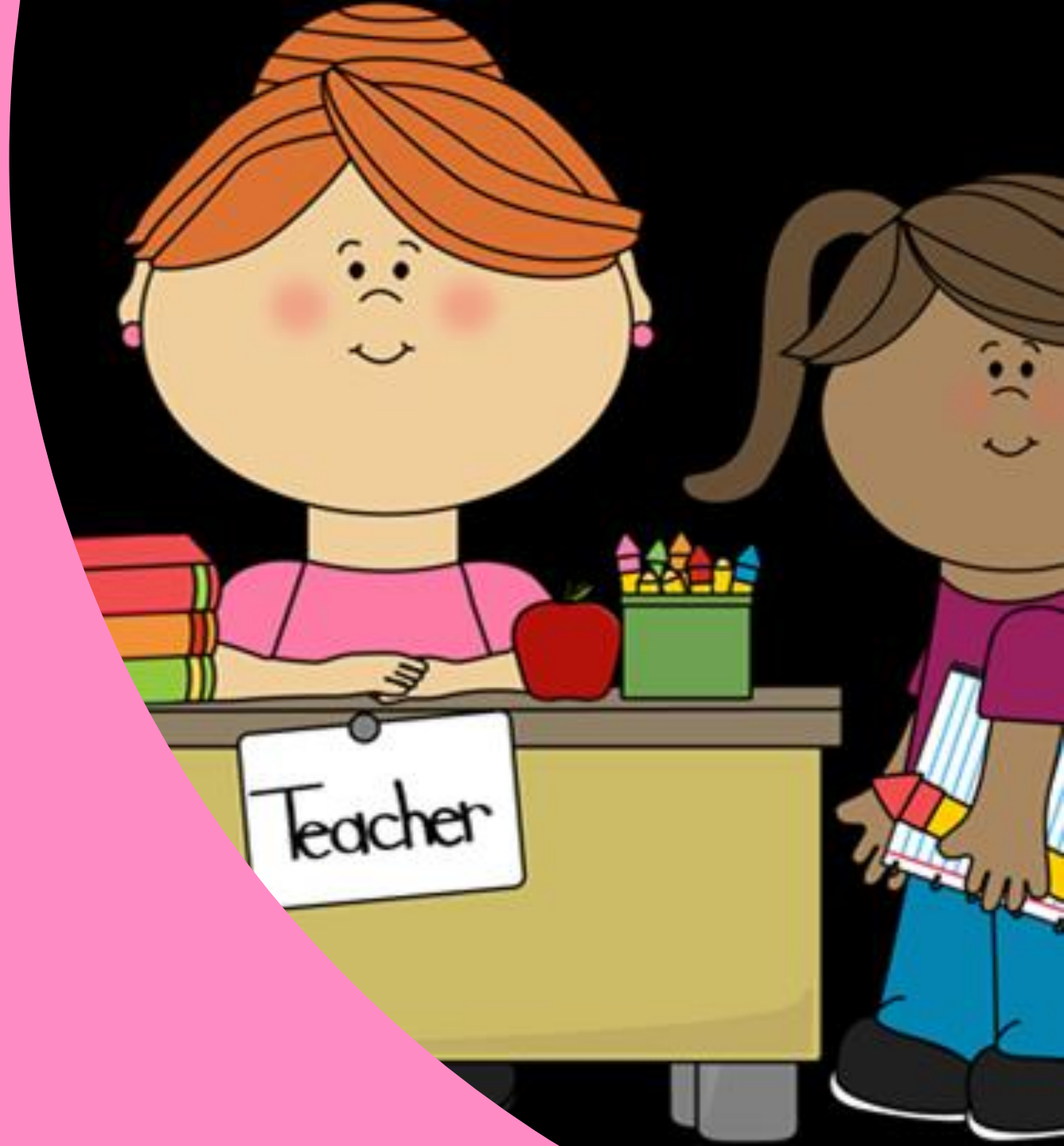

Today we are learning:

- English
- Maths
- Science
- Optional extras

Form II Home Learning Reminders

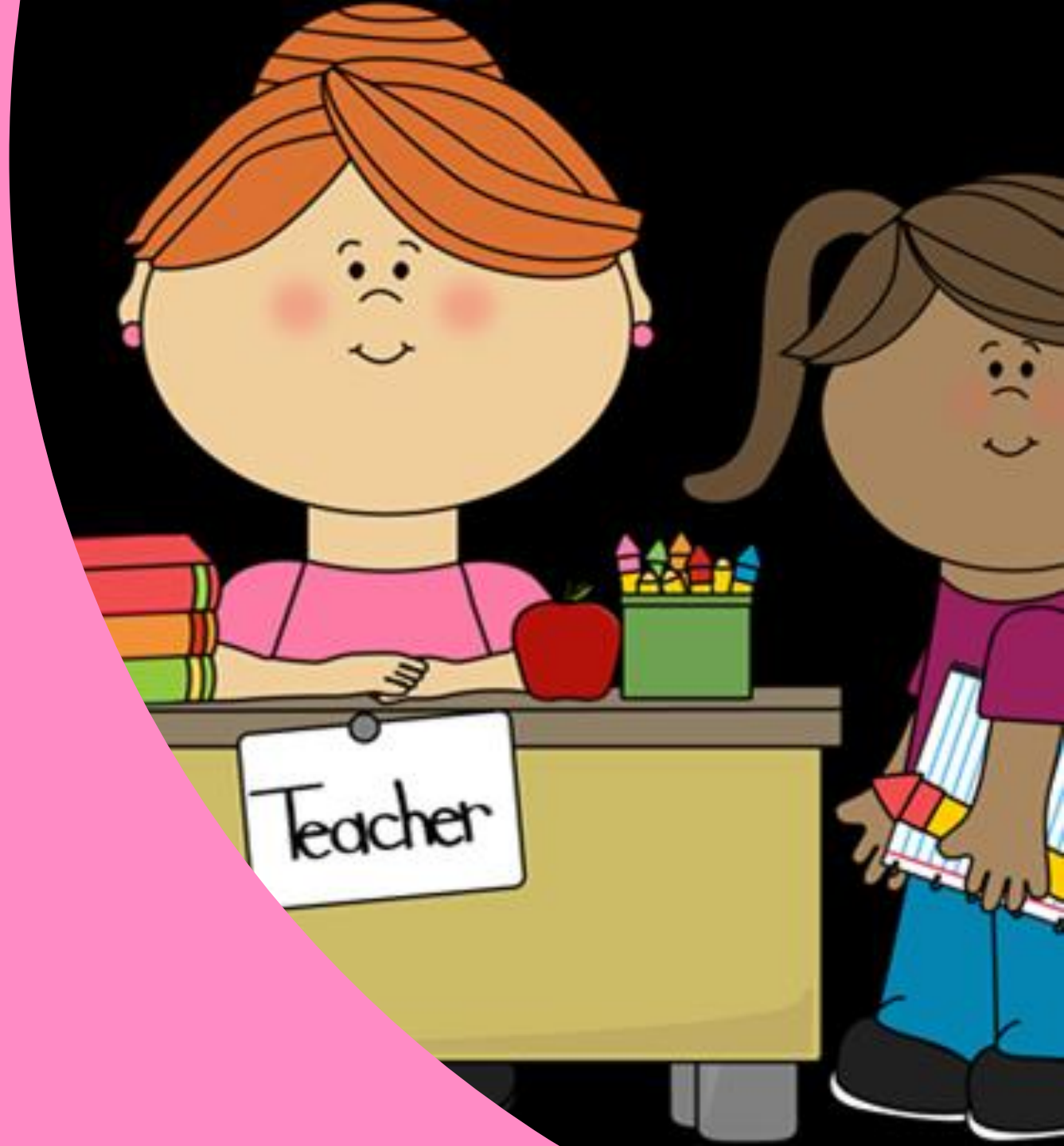

- Don’t forget to read every day to an adult or sibling!
- Practice your times tables every day!
- Continue to practice your spellings!
- Work through your maths bond and arithmetic books at your own pace.

Form II Useful Resources

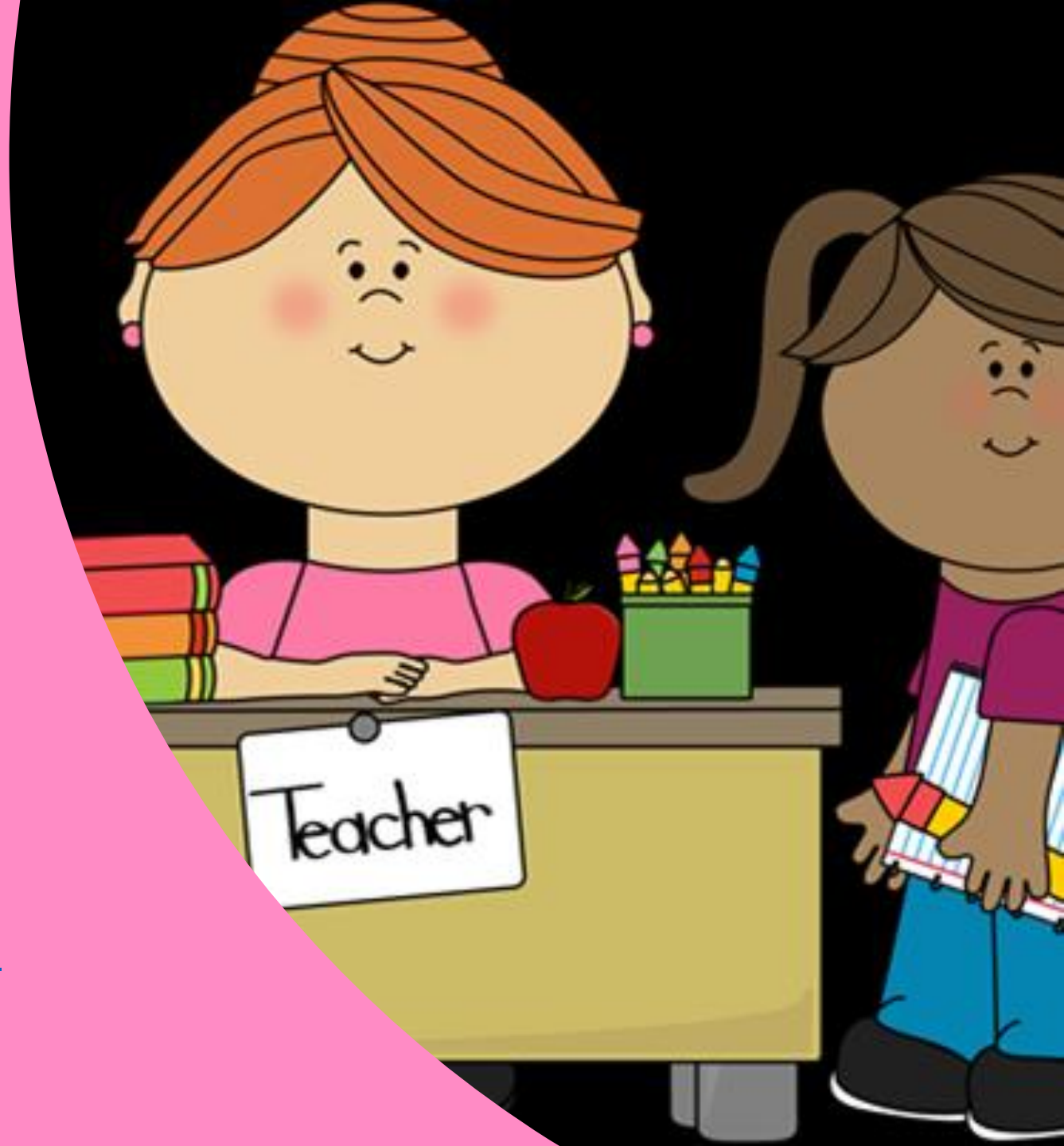

- https://www.bbc.co.uk/teach/supermovers Times tables, grammar and just for fun!
- https://www.topmarks.co.uk/maths-games/7-11-years/ordering-and-sequencing-numbers Maths games
- https://www.bbc.co.uk/teach/ks2-english/zbrwnrd English additional resources
- https://www.bbc.co.uk/teach/ks2-maths/zm9my9q Maths additional resources
- https://swiggle.org.uk/ Child safe search engine
- https://www.twinkl.co.uk/go/lessons/view/arithmagic Arithmagic game. Code: TA5810

English

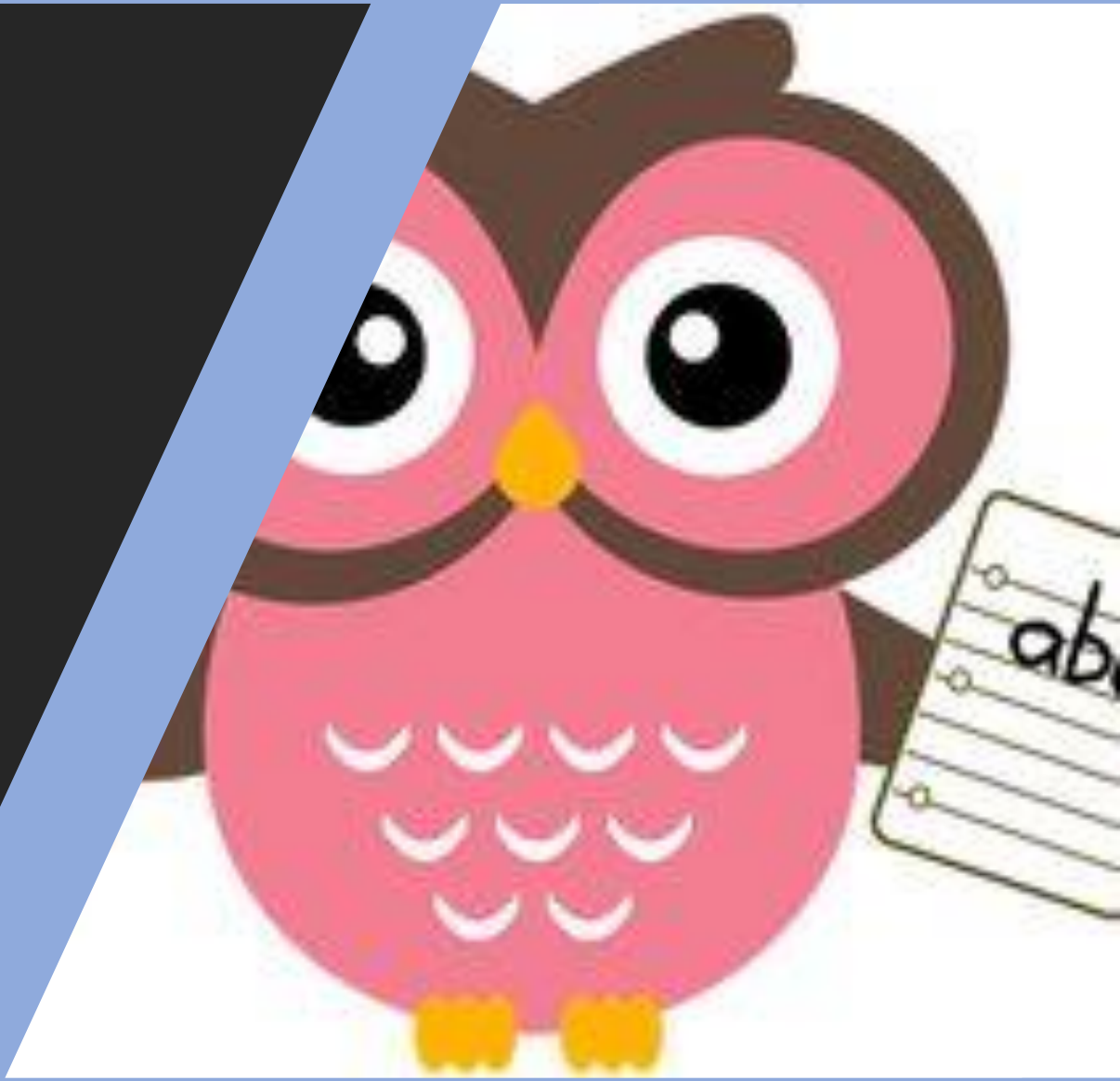

LO: To use commas to write a list

English

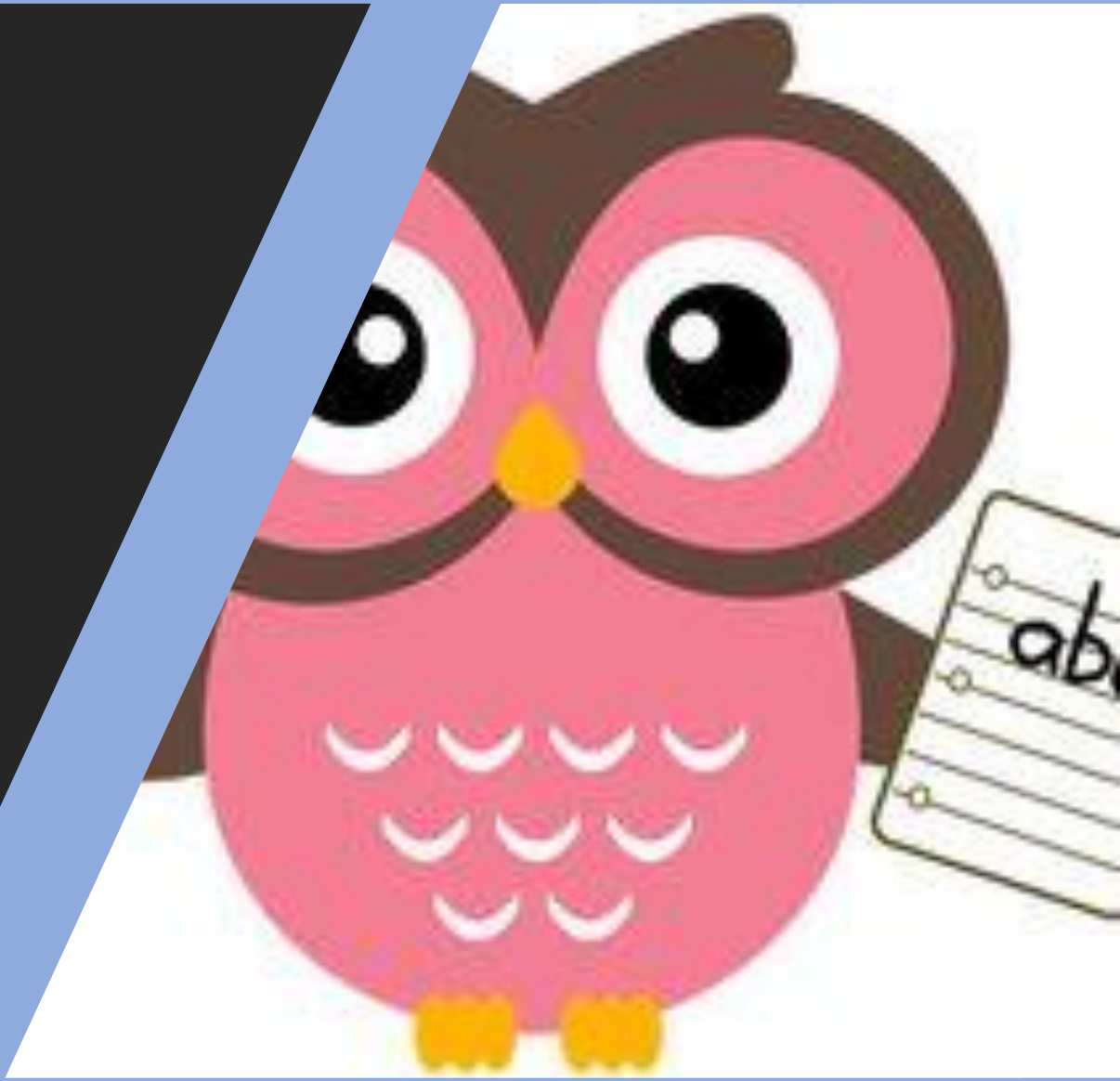

LO: To use commas to write a list

Write the date and learning objective in your lined book now!

What is a List?

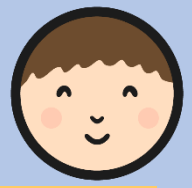

Commas are one of the most commonly used punctuation marks
in English.

A comma tells a reader to take a short pause when they are reading but not as long as a full stop.

Practise reading out loud with the following paragraph, thinking about what to do when you reach a full stop or a comma.

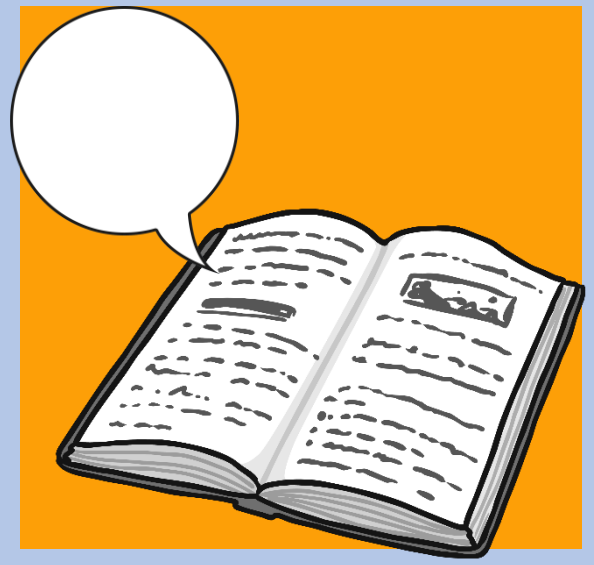

The parrot was bright, blue and beautiful. He had green wings, a silver beak and yellow feet.

Commas vs Full Stops

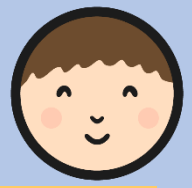

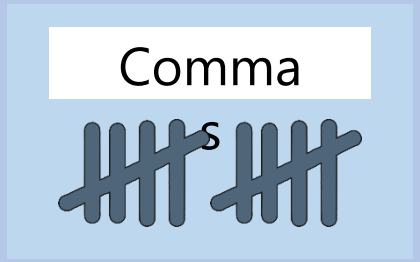

Comma hunt – pick a page of your reading book and see how many commas you can count. Which are there more of - commas or full stops?

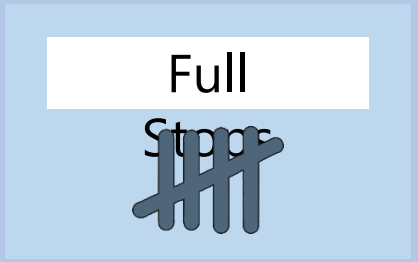

Read the words in your head – can you pause in the right places for the right amount of time?

Commas have lots of uses in English - today we will be looking at how commas are used to separate items on a list.

What is a List?

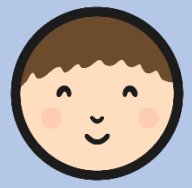

A list is a collection of items, words or phrases.
Can you think of any occasions when we use lists?

When we use lists in our writing, we need to turn them into
full sentences.

- Could you get to the end of the sentence without running out of breath?
- Did the sentence sound nice or have a boring rhythm to it?

We could do this using 'and' to link all of the items together but there are problems with this. Read the list below out loud:

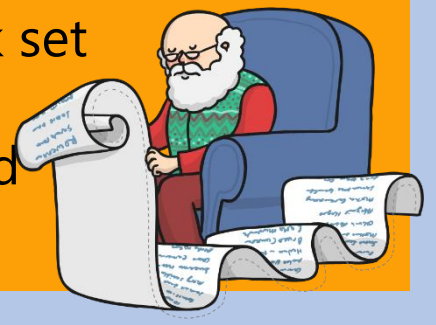

Dear Santa, for Christmas I would like a bike and a laptop and a dog and a horse and a teddy bear and a building brick set and a pencil sharpener and a trumpet.

Commas to the Rescue!

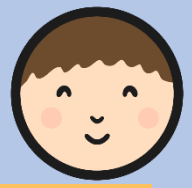

Replacing the ‘and’s with commas will give your reader a pause for breath and give your sentence much more character.
Always use ‘and’ just before the last item in the list, to finish your sentence correctly!

Look at this example:

The superhero wore a cape, ~~and~~ gloves, ~~and~~ a mask and boots.

The superhero wore a cape, gloves, a mask and boots.

WANTED

Unnecessary Commas

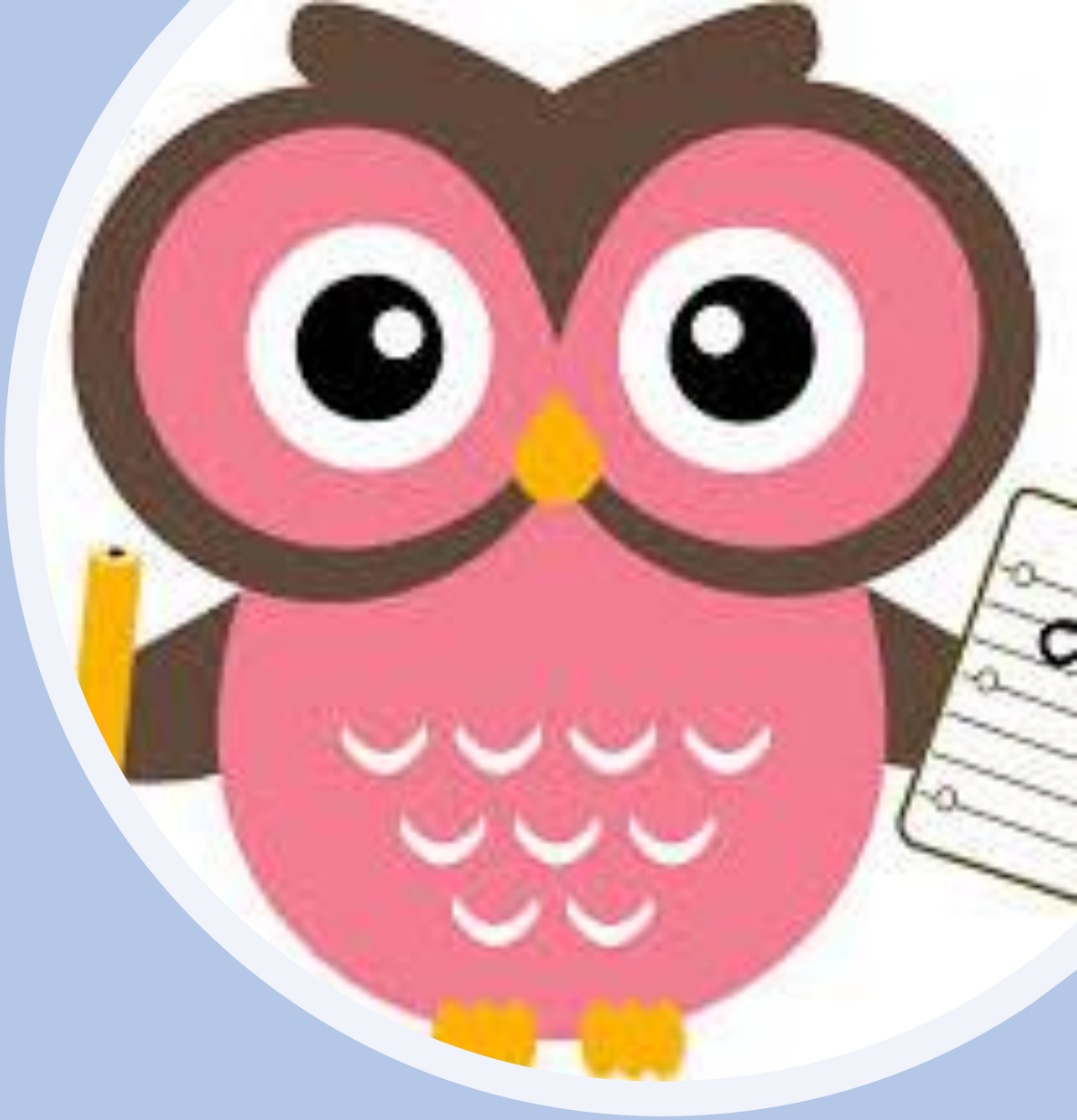

I would like to go, shopping, for, some, trousers, a, top, some, trainers, and, a, cap.

Don't use too many!

Which commas are not needed?

Choose the sentence that uses commas correctly!

No need to write this in your lined book, a scrap piece of paper will do.

You can check your answers at the end!

a) I had chicken, rice and vegetables for dinner.

b) I had chicken rice and vegetables for dinner.

c) I had, chicken, rice, and vegetables for dinner.

a) I had chicken, rice and vegetables for dinner.

b) I had chicken rice and vegetables for dinner.

c) I had, chicken, rice, and vegetables for dinner.

Using Commas in a List Task Cards 2

a) This year John is playing football cricket and volleyball.

b) This year John, is playing football cricket, and volleyball.

c) This year John is playing football, cricket and volleyball.

twinkl.com

Using Commas in a List Task Cards 3

a) My mum, planted peppers, tomatoes and courgette, in the garden.

b) My mum planted peppers, tomatoes and courgette in the garden.

c) My mum planted peppers tomatoes and courgette in the garden.

twinkl.com

Using Commas in a List Task Cards 4

a) Timothy's favourite colours are blue orange yellow and green.

b) Timothy's favourite colours are blue, orange, yellow and green.

c) Timothy's favourite colours, are blue, orange, yellow and green.

Using Commas in a List Task Cards 5

a) The dog likes to fetch, run and swim.

b) The dog likes to fetch run and swim.

c) The dog, likes, to fetch run, and swim.

Using Commas in a List Task Cards 6

a) Jacqueline went to the park the shops the doctor and the supermarket today.

b) Jacqueline went to the park, the shops, the doctor and the supermarket today.

c) Jacqueline went to the, park the, shops the, doctor and the, supermarket today.

Using Commas in a List Task Cards 7

a) Before school we need to take a shower brush our hair and eat breakfast.

b) Before school we need, to take a shower, brush our hair and, eat breakfast.

c) Before school we need to take a shower, brush our hair and eat breakfast.

Using Commas in a List Task Cards 8

a) He missed numbers two, six and eight on his homework.

b) He missed numbers two six and eight on his homework.

c) He missed, numbers, two six, and eight on his homework.

Using Commas in a List Task Cards 9

a) Marc, ate popcorn ice-cream a hotdog and candy floss at the fair.

b) Marc ate popcorn ice, cream a hotdog and candy, floss at the fair.

c) Marc ate popcorn, ice-cream, a hotdog and candy floss at the fair.

Using Commas in a List Task Cards 10

a) My beach bag includes a hat, sunscreen, sunglasses and a towel.

b) My beach bag, includes a hat, sunscreen, sunglasses, and a towel.

c) My beach bag includes a hat sunscreen sunglasses and a towel.

Using Commas in a List Task Cards 11

a) Jasmine has a dog, a cat and a hamster.

b) Jasmine has a dog, a cat, and a, hamster.

c) Jasmine has a, dog a, cat and a hamster.

Using Commas in a List Task Cards 12

a) The kids must clean their rooms do the dishes, and clean up the living room before they can go outside.

b) The kids must clean, their rooms, do the dishes, and clean up the living room before they can go outside.

c) The kids must clean their rooms, do the dishes and clean up the living room before they can go outside.

Using Commas in a List Task Cards 13

a) Everyone loved the decorations, food and games, at the party.

b) Everyone loved the decorations, food, and games at the party.

c) Everyone loved the decorations, food and games at the party.

a) April's dad made hotdogs hamburgers and corn on the BBQ.

b) April's dad made hotdogs, hamburgers and corn on the BBQ.

c) April's dad made hotdogs, hamburgers, and corn, on the BBQ.

Using Commas in a List Task Cards

Answers

1.a	8.a
2.c	9.c
3.b	10.a
4.b	11.a
5.a	12.c
6.b	13.c
7.c	14.b

Book task

Write a shopping list for each child. The first one has been done for you.

Remember to write in full sentences, like the example!

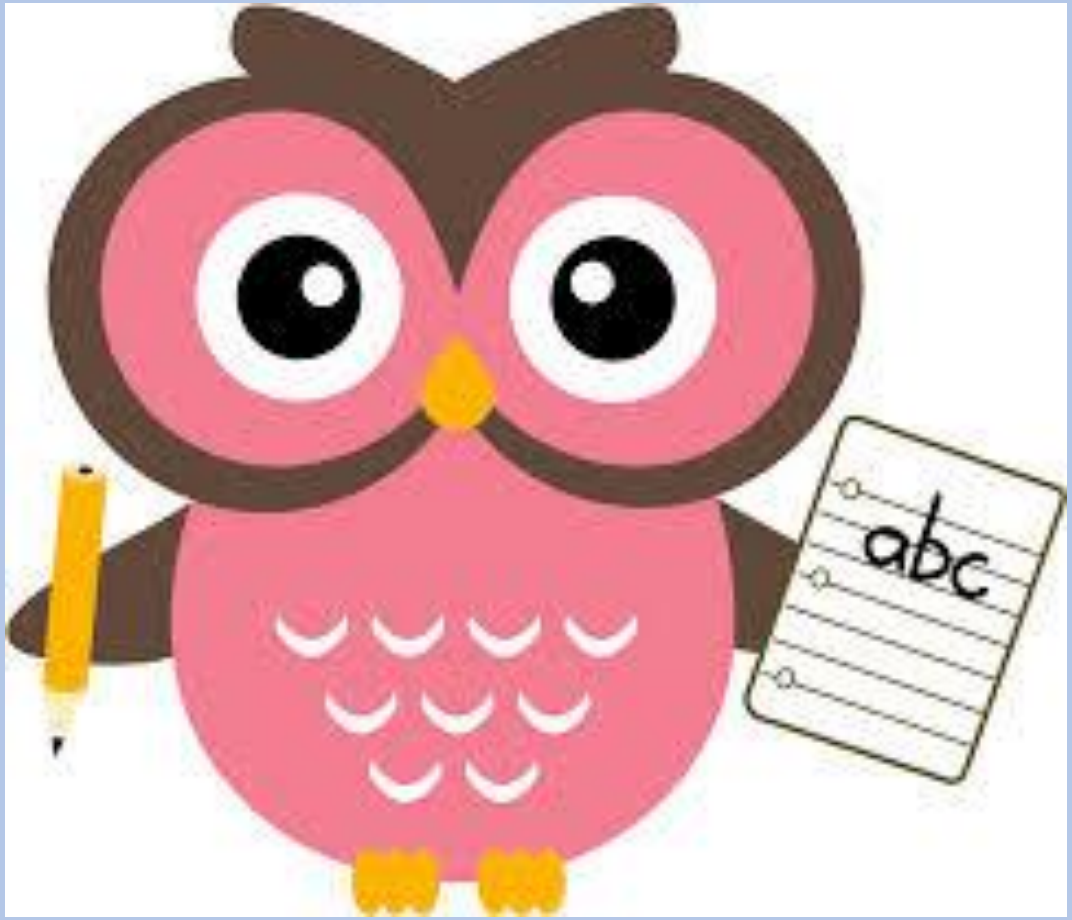

Example:

Des

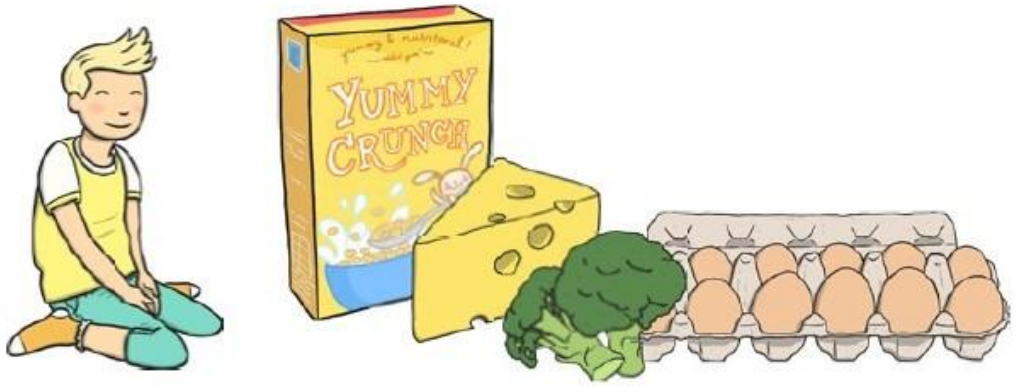

Des went shopping and bought eggs, broccoli, cheese and cereal.

Now it’s your turn!

Simone

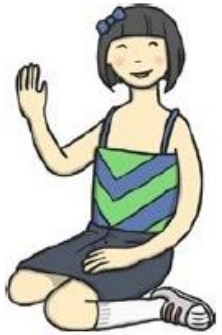

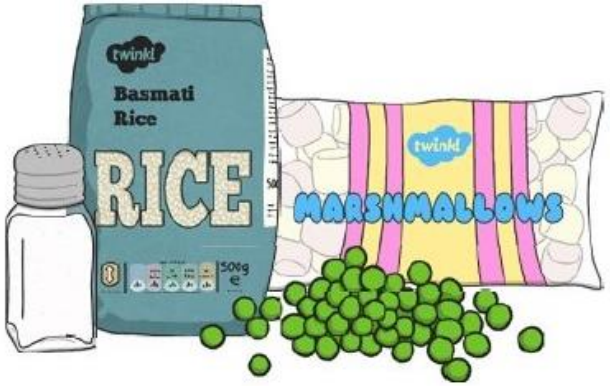

Simone went shopping and bought...

_____

_____

_____

Artem

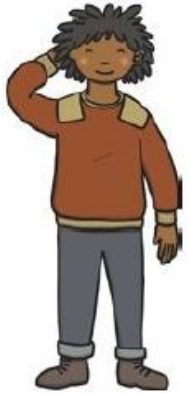

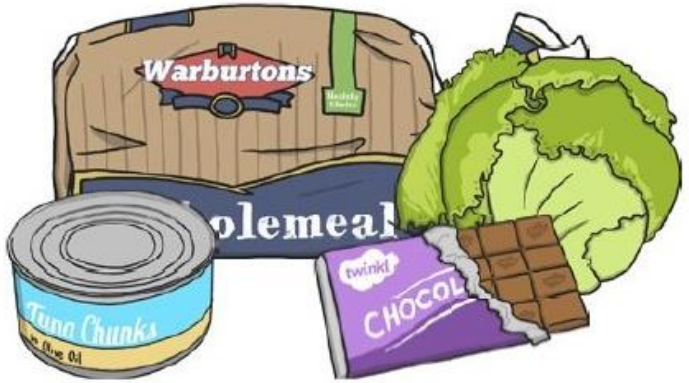

Artem went shopping and bought…

_____

_____

_____

Venetta

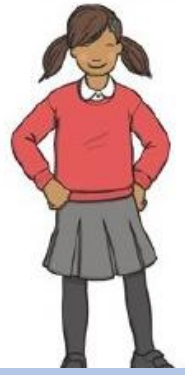

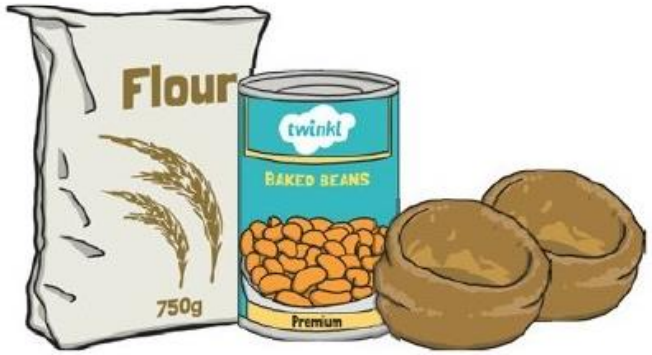

Venetta went shopping and bought…

_____

_____

_____

Karen

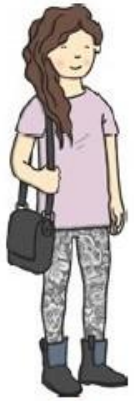

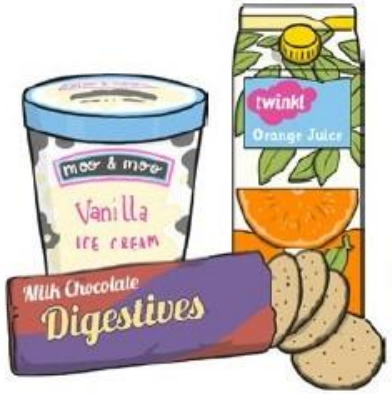

Karen went shopping and bought…

_____

_____

_____

Wahab

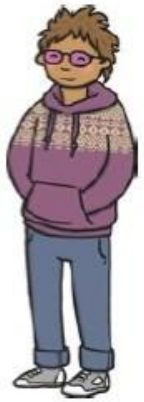

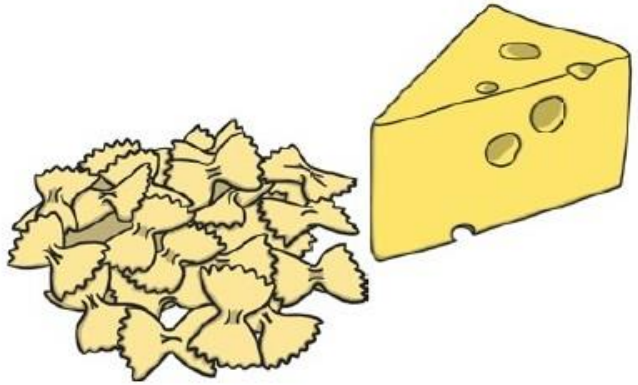

Wahab went shopping and bought…

_____

_____

_____

Answers!

Simone

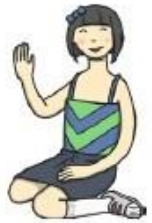

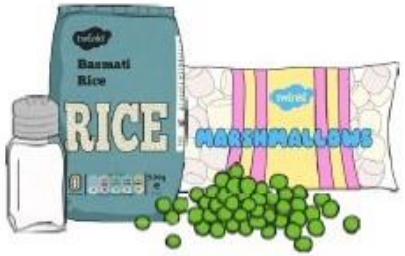

Simone went shopping and bought…

salt, marshmallows, rice and peas.

Artem

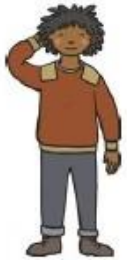

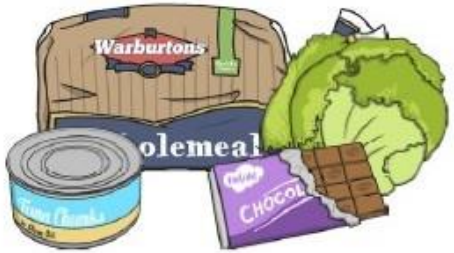

Artem went shopping and bought…

tuna, lettuce, bread and chocolate.

Venetta

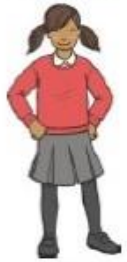

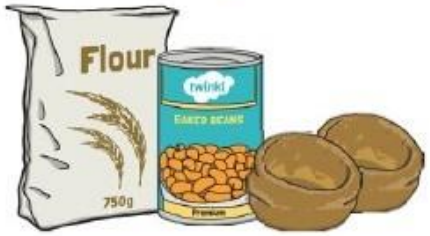

Venetta went shopping and bought…

flour, baked beans and Yorkshire puddings.

Karen

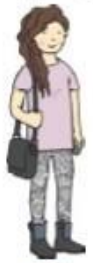

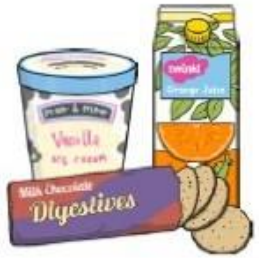

Karen went shopping and bought…

orange juice, chocolate biscuits and ice cream.

Wahab

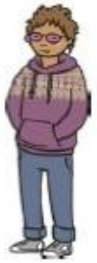

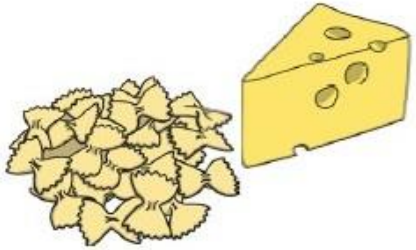

Wahab went shopping and bought…

pasta and cheese.

Optional extra task

- We can use lists in our stories!
- We can describe settings and characters using something called “power of 3”.
- Write 3 adjectives in a list to describe something in more detail.
- Have a look at the example and then try your own in your lined book!

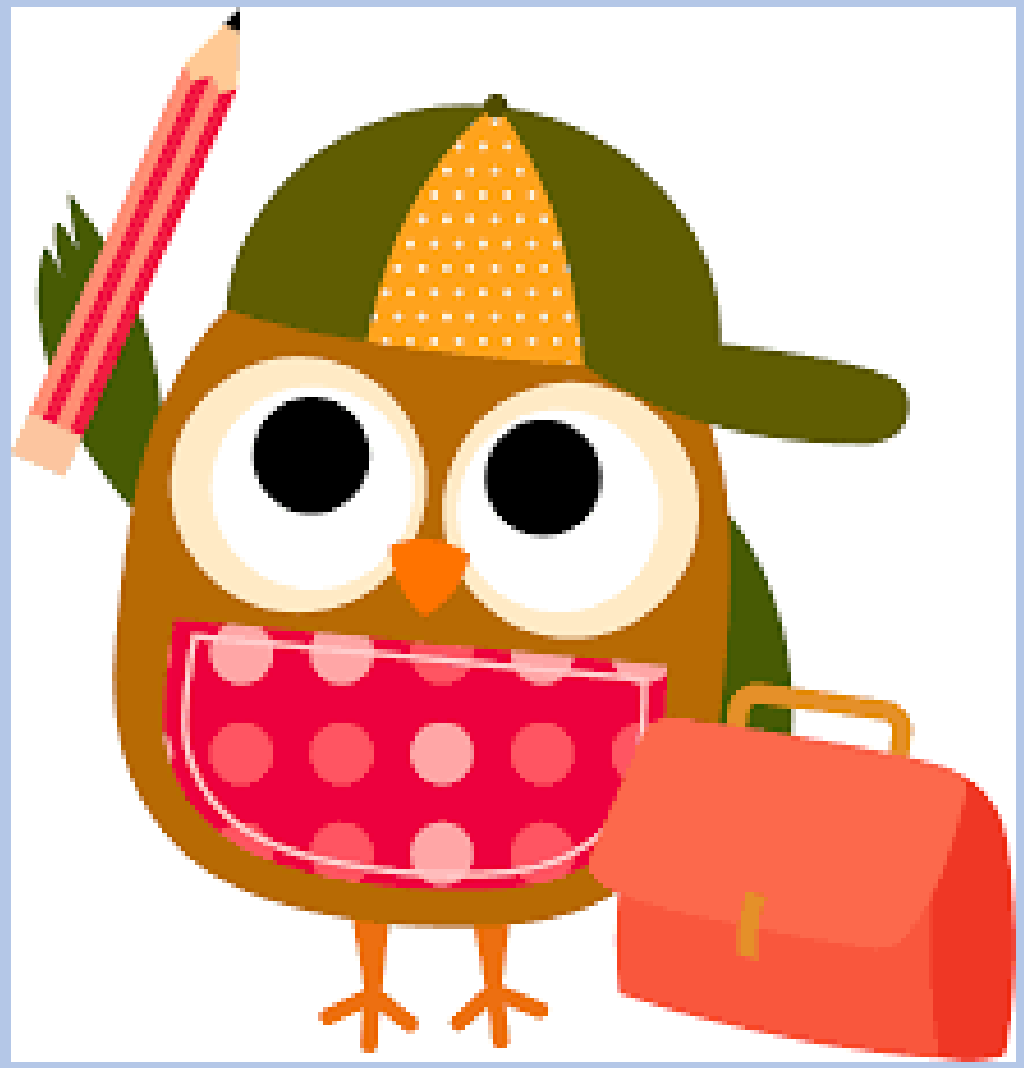

Lists of three adjectives or phrases can be used to describe a scene. They are sometimes called 'sentences of three'. Can you write sentences of three to describe the following pictures? There are two examples for the first picture.

e.g.

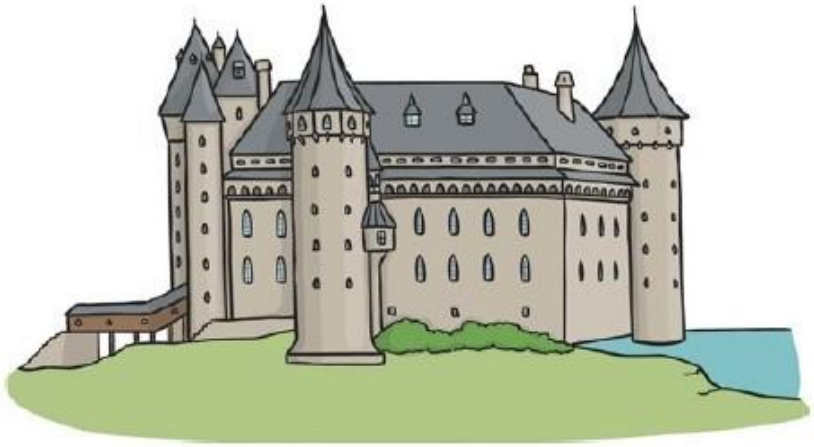

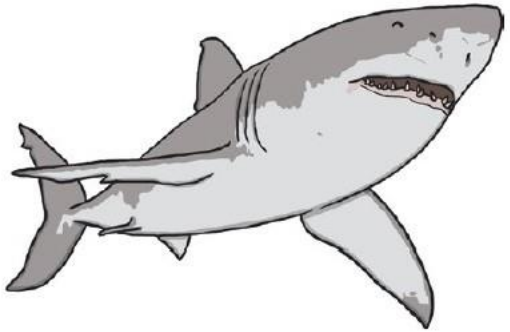

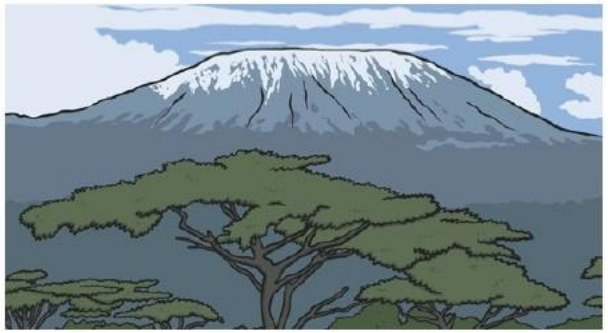

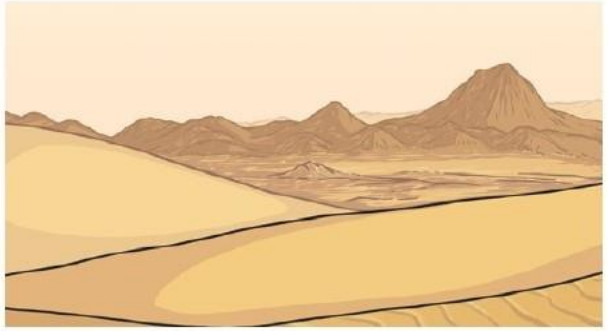

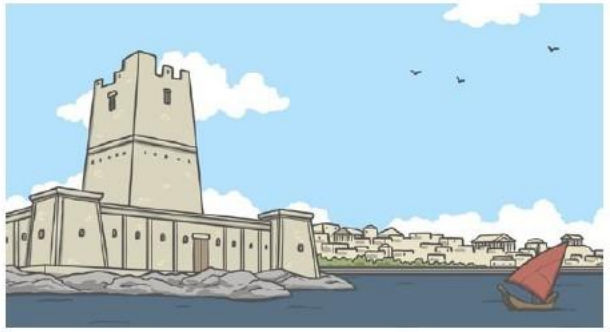

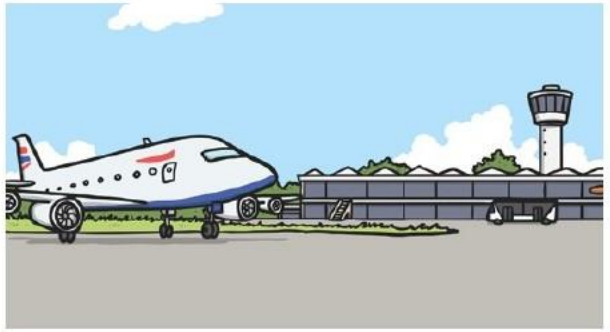

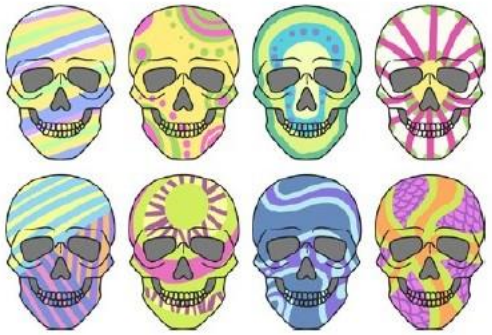

The castle was huge, strong and safe.

The castle had towering turrets, strong walls and secret windows.

English

LO: To use commas to write a list.

How did you find this lesson? Colour a small traffic light at the end of your work.

Red = I didn’t understand
Yellow = I need a bit more practice
Green = Got it!

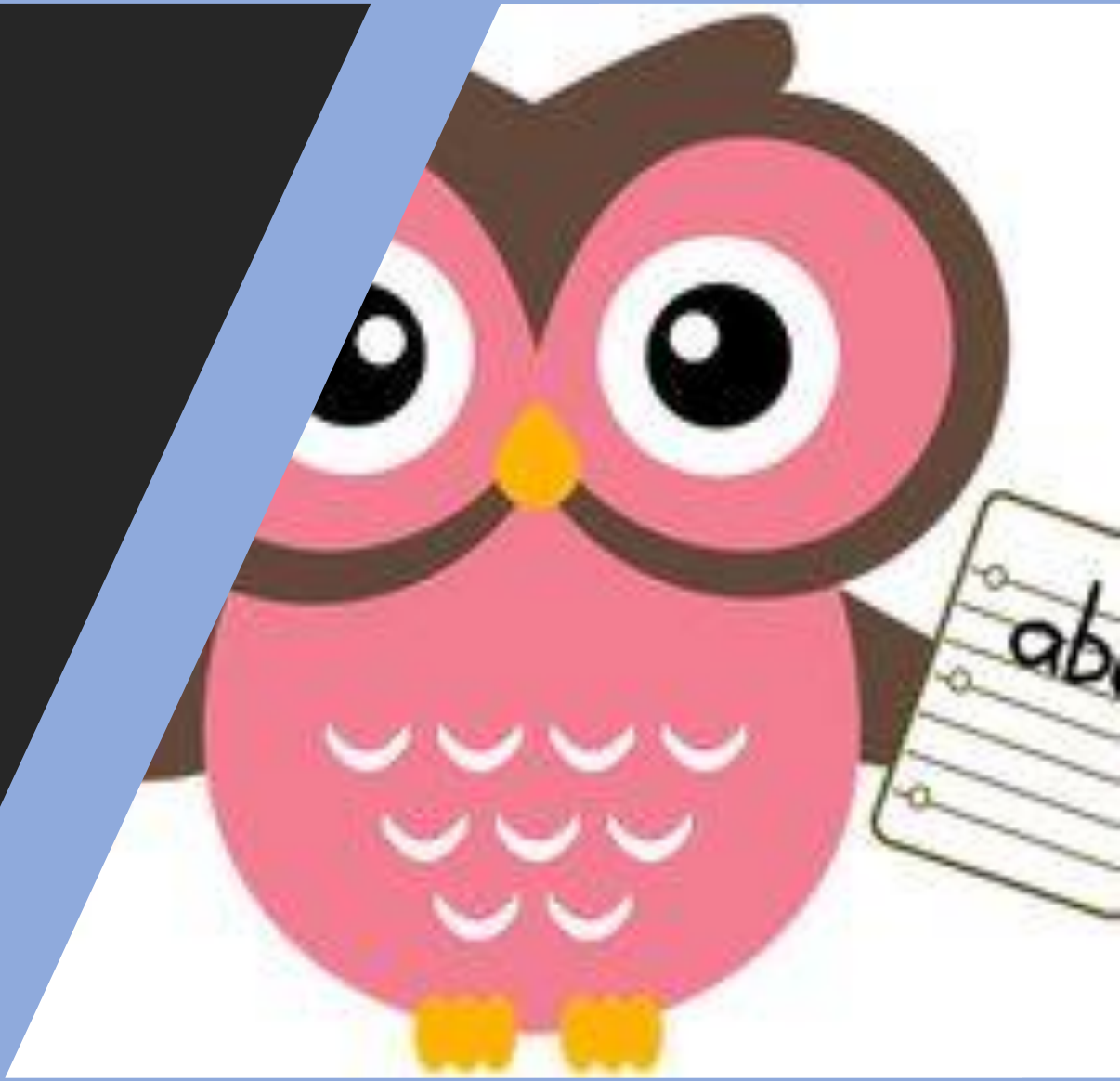

Maths

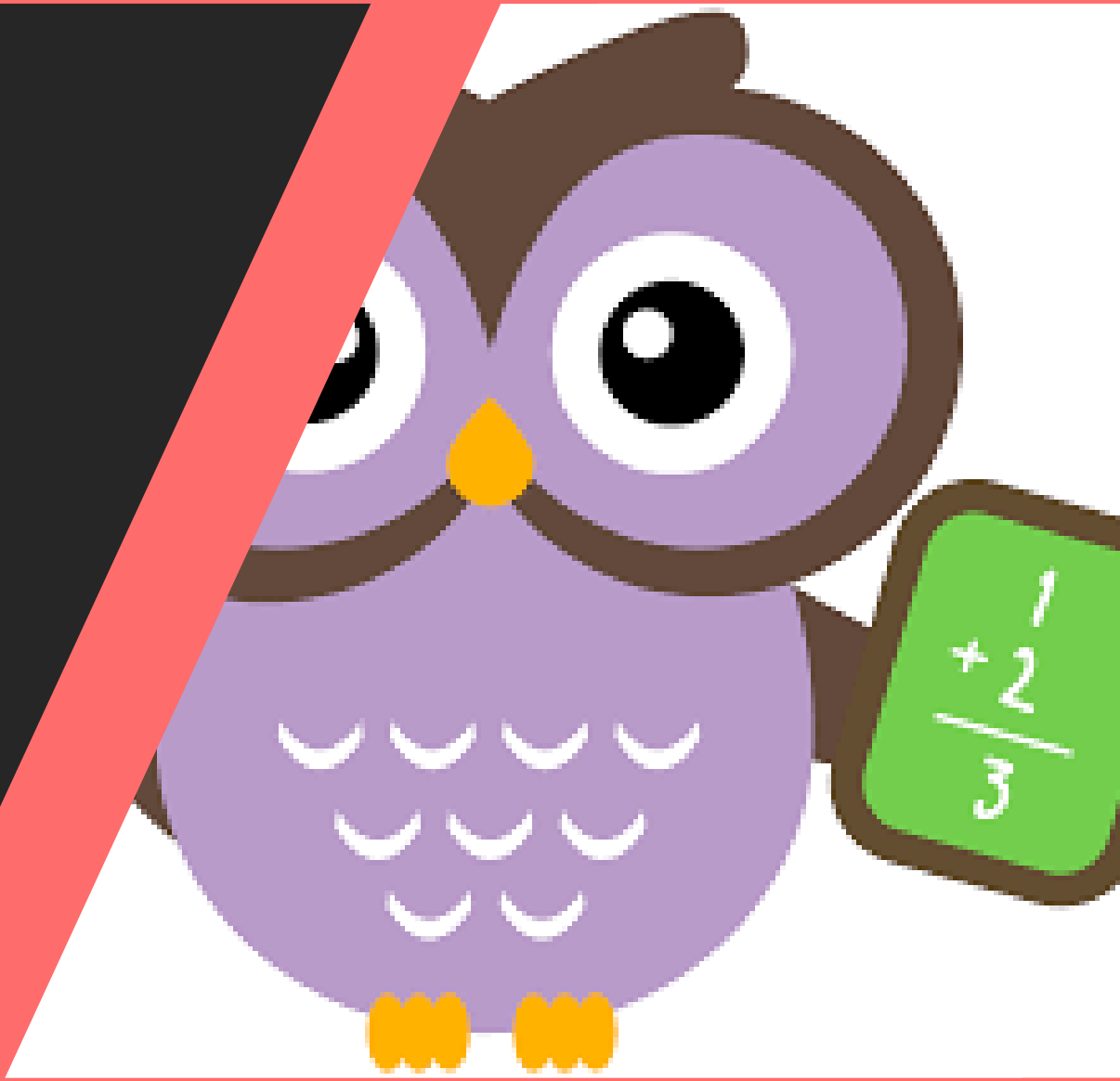

LO: To choose the correct unit of measure

Maths

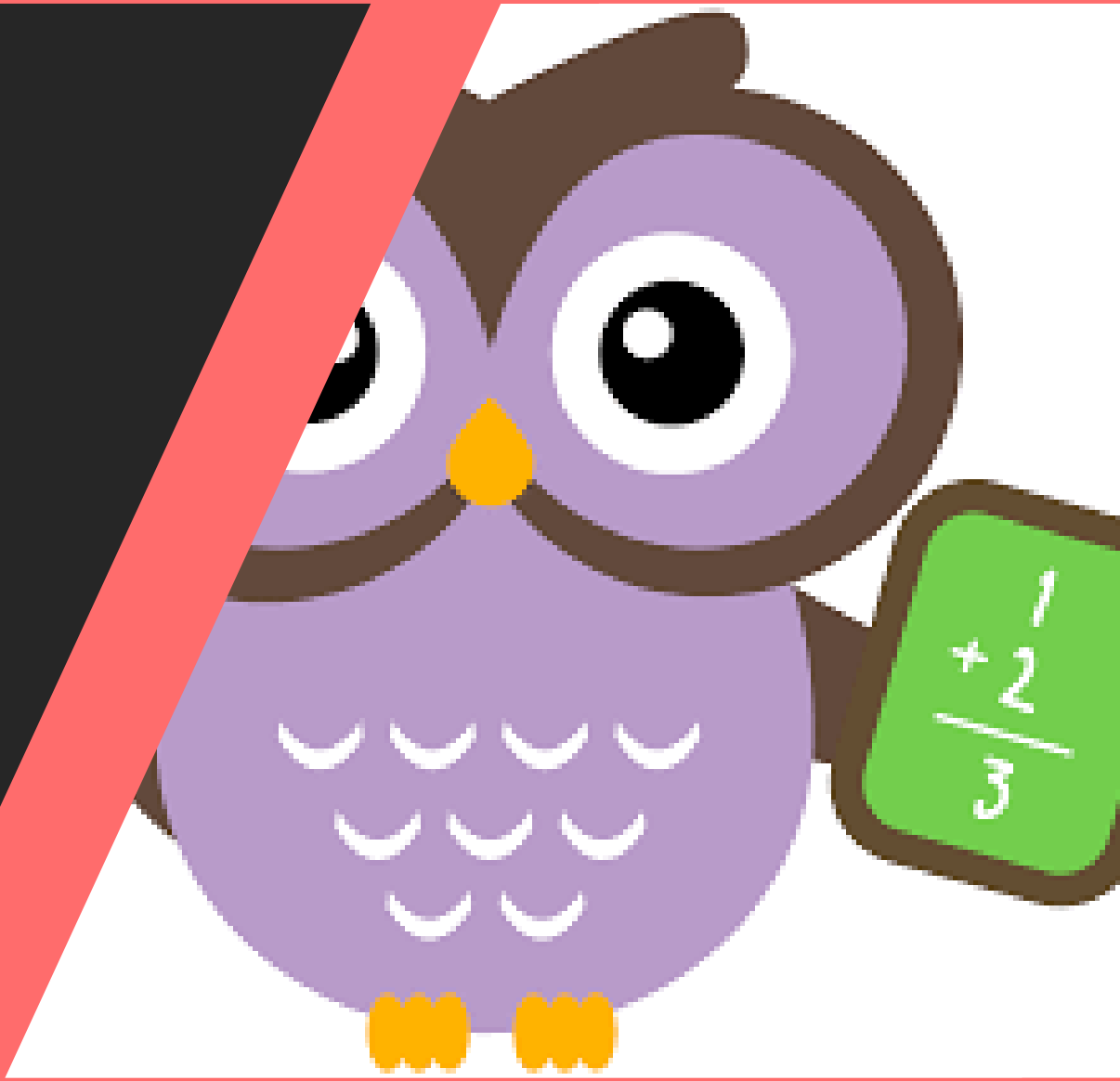

LO: To choose the correct unit of measure

Write the date and learning objective in your squared book now!

Let’s Recap!

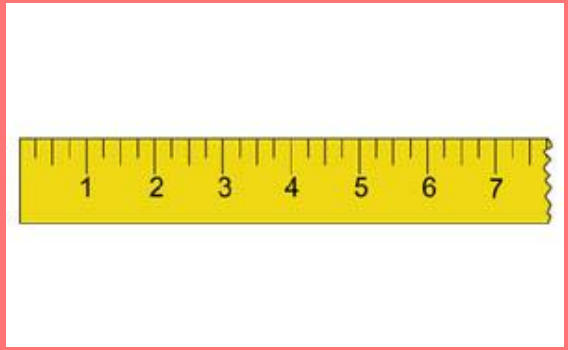

Length = How long something is. We measure length in mm, cm or m (millimetres, centimetres or meters)

Capacity = how much liquid a container can hold. We measure capacity in ml or L (millilitres or litres)

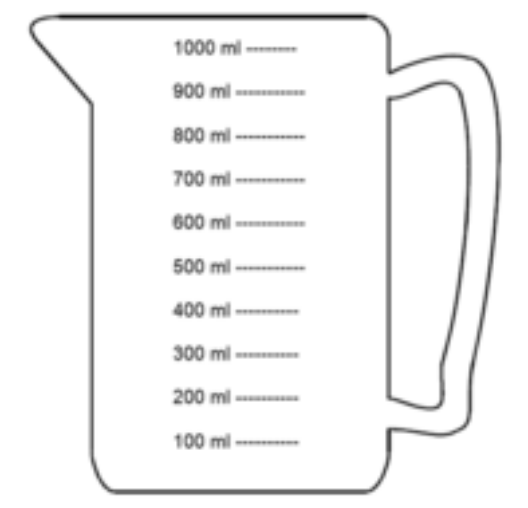

Mass = how heavy something is. We measure mass in g and Kg (grams or kilograms)

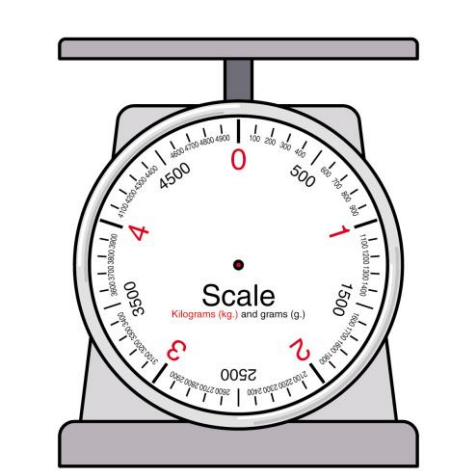

Which Unit would you choose to measure the following items?

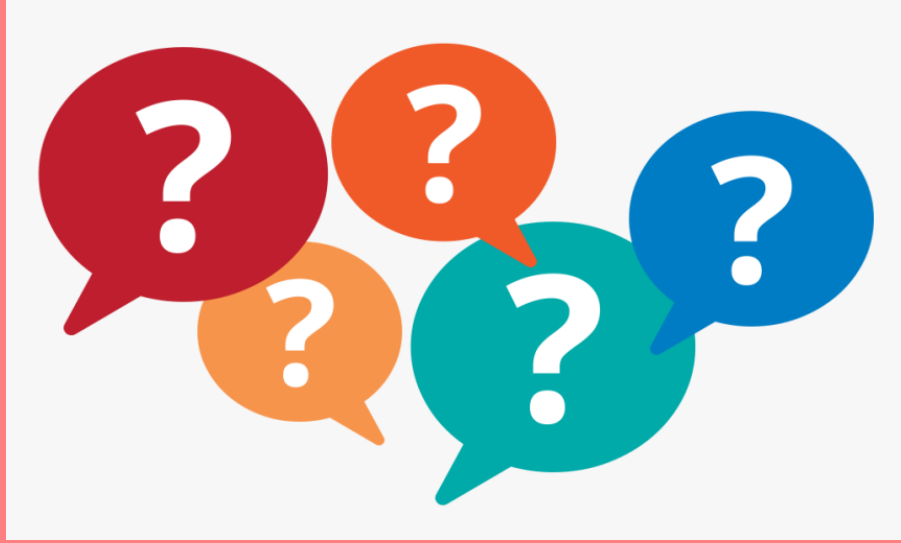

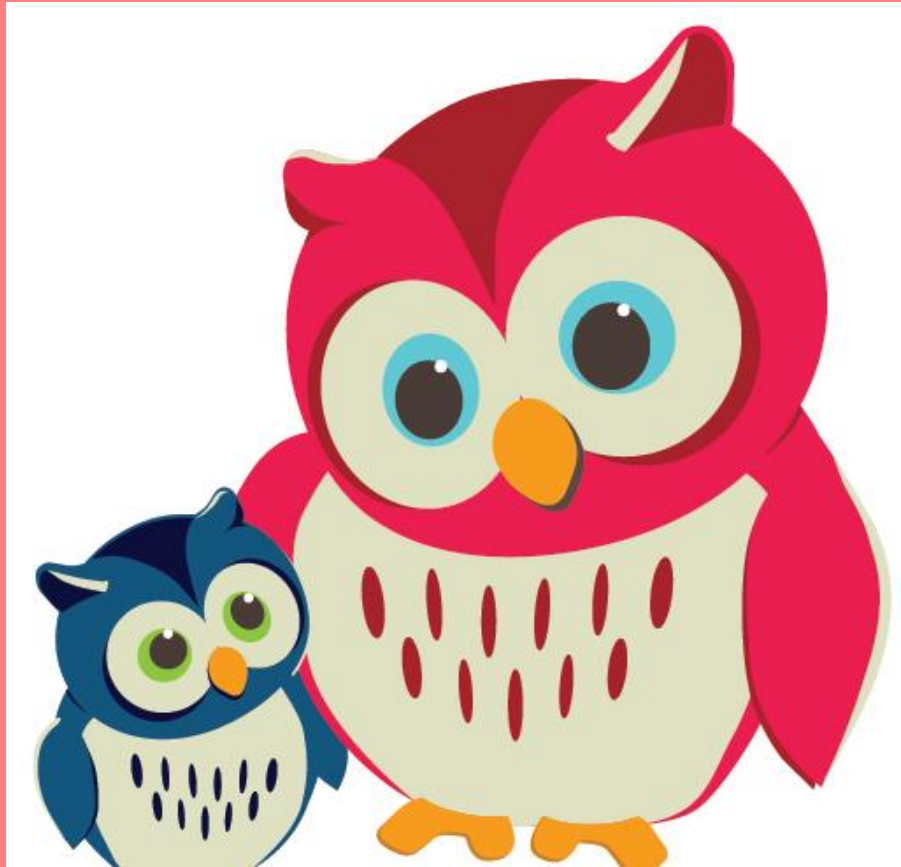

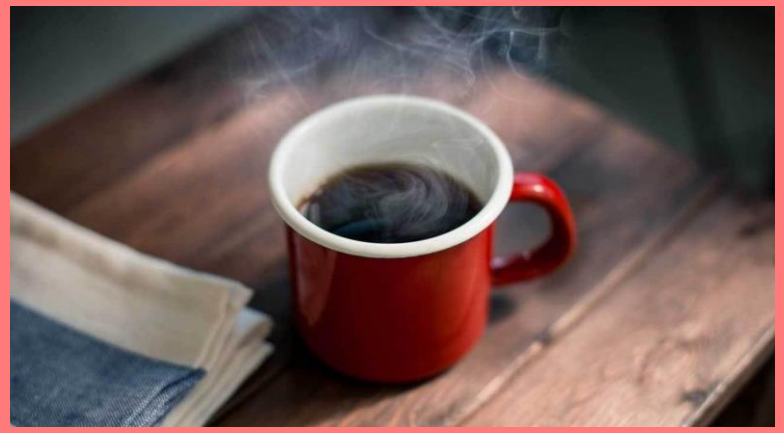

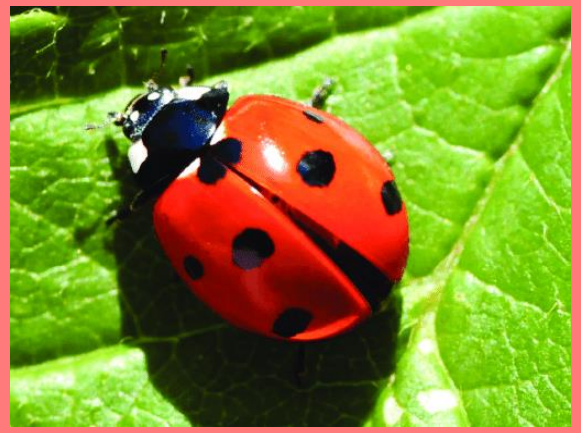

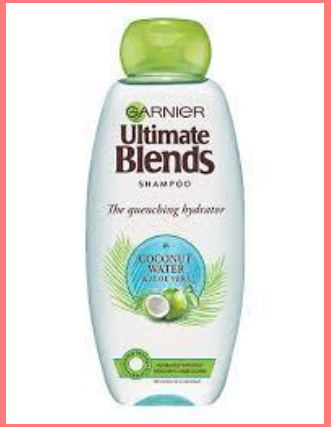

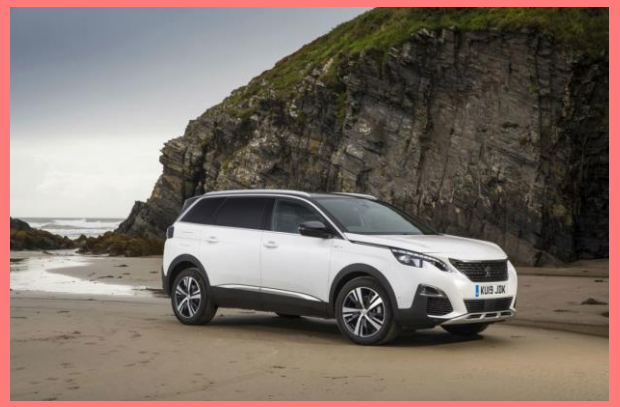

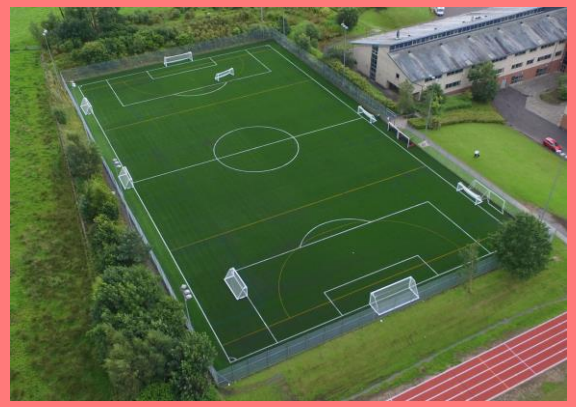

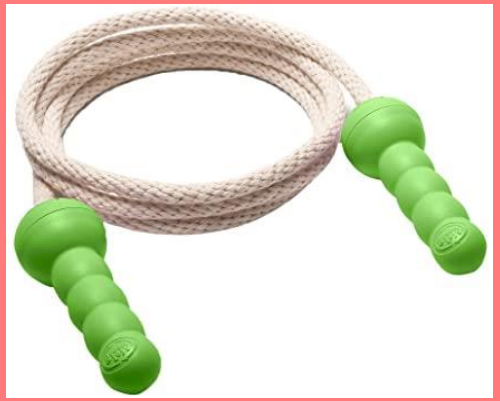

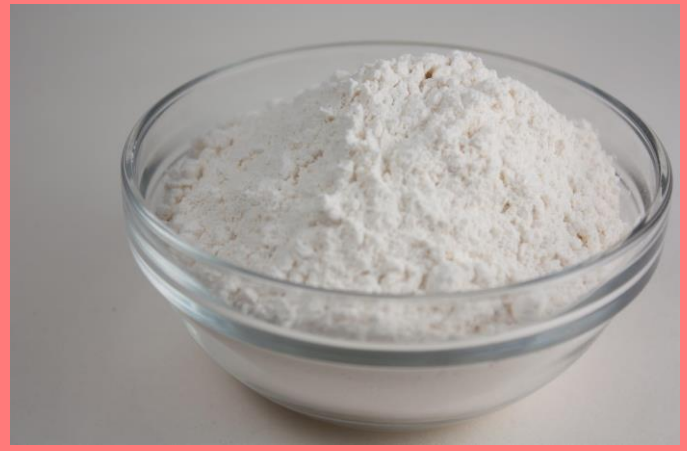

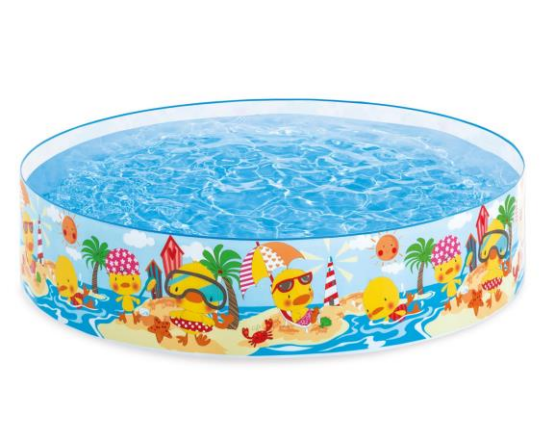

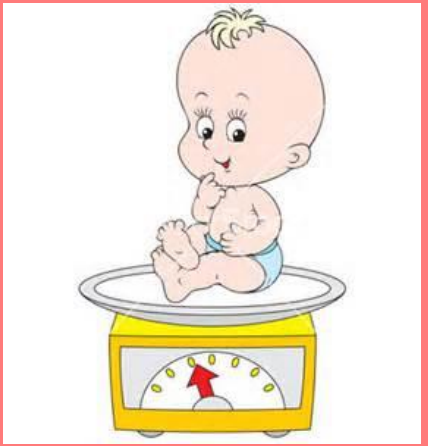

- You could print the following slide and label the pictures, or you could tell someone in your family the answers!

GARNIER
Ultimate Blends
SHAMPOO
The quenching hydrator
COCONUT WATER & ALOE VERA

Book tasks

Can you complete the chilli challenges for measurement?

Choose one chilli, two chillies or even three chillies if you're feeling super confident!

You could print the slides, cut out the chilli challenges and stick them in your book, or you could copy the question carefully instead.

- ***You can check your answers at the end!***

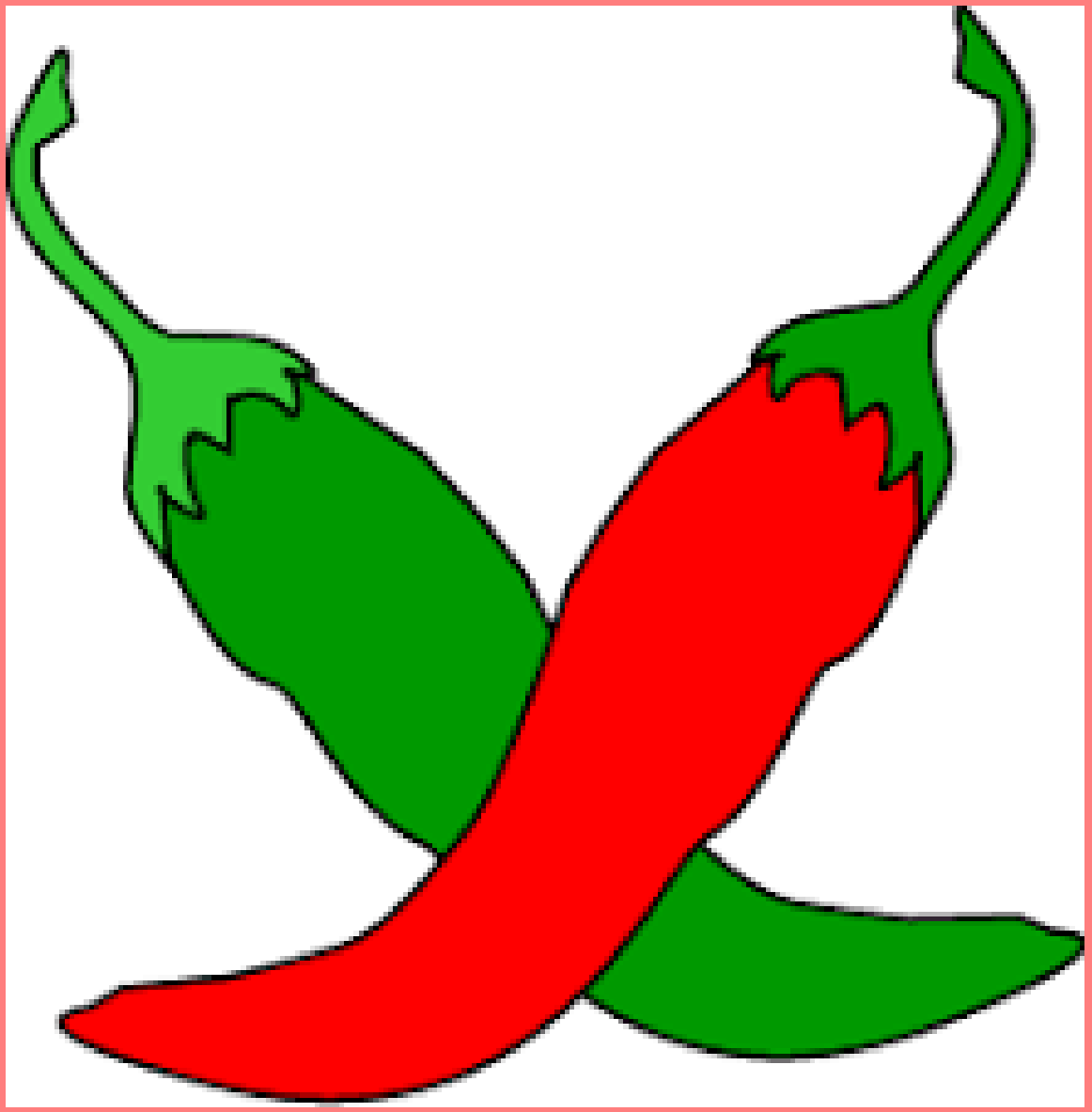

One Chilli

Measurement

Nice and Spicy!

Measures

Measure, compare, add and subtract: lengths (m/cm); mass (kg/g); volume/capacity (l/ml).

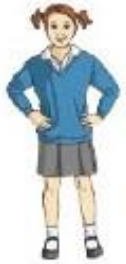

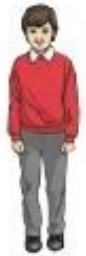

Alana
1m 27cm

Kris
1m 23cm

Who is the tallest? What is Alana's height in centimetres?

twinkl.com

One Chilli

Measurement

Nice and Spicy!

Measures

Measure, compare, add and subtract: lengths (m/cm); mass (kg/g); volume/capacity (l/ml).

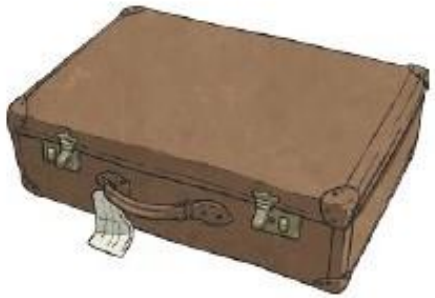

13kg

The weight limit for the suitcase is 12kg. What weight needs to be taken out?

twinkl.com

One Chilli

Measurement

Nice and Spicy!

Measures

Measure, compare, add and subtract: lengths (m/cm); mass (kg/g); volume/capacity (l/ml).

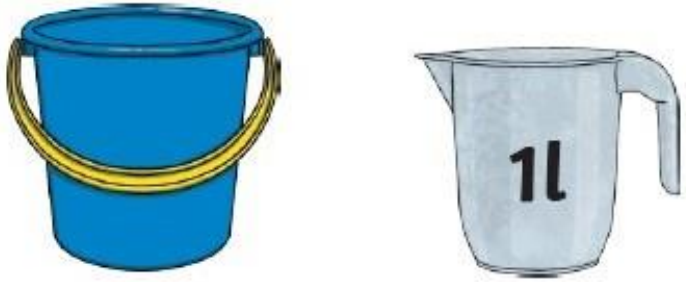

The bucket is filled by pouring five jugs of water.
How much water does the bucket hold?

twinkl.com

Two chillies

Measurement

It's Getting Hot!

Measures

Measure, compare, add and subtract: lengths (m/cm); mass (kg/g); volume/capacity (l/ml).

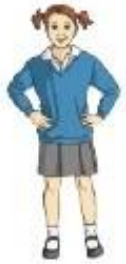

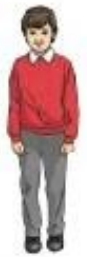

Alana
1m 27cm

Kris
1m 23cm

Who is the tallest? What is the difference in height?

twinkl.com

Two chillies

Measurement

It's Getting Hot!

Measures

Measure, compare, add and subtract: lengths (m/cm); mass (kg/g); volume/capacity (l/ml).

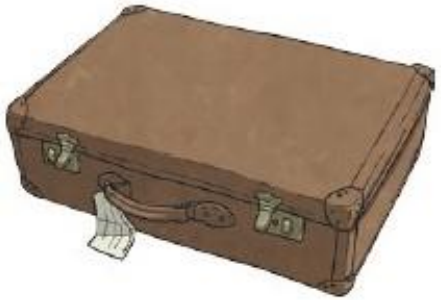

13kg 400g

The weight limit for the suitcase is 12kg. What weight needs to be taken out?

Two chillies

Measurement

It's Getting Hot!

Measures

Measure, compare, add and subtract: lengths (m/cm); mass (kg/g); volume/capacity (l/ml).

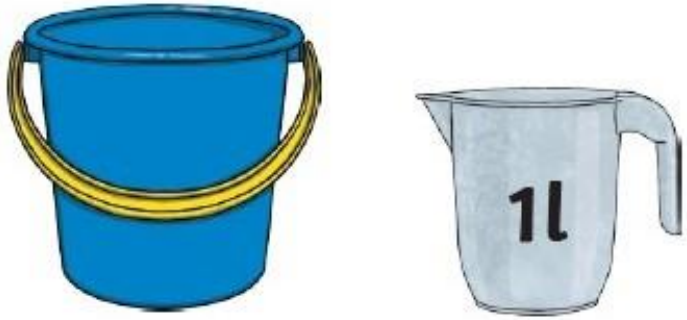

The bucket holds five times more water than the jug.
How much water does the bucket hold?

twinkl.com

Three chillies

Measurement

Burning Up!

Measures

Measure, compare, add and subtract: lengths (m/cm); mass (kg/g); volume/capacity (l/ml).

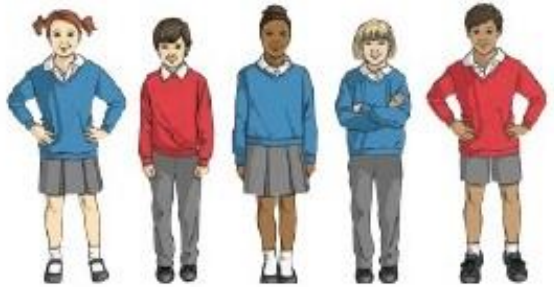

Add 1m26cm and 1m 32cm to two of the children.

Bobby is 3cm shorter than the tallest person in the line. How tall is Bobby? Write the heights in order smallest to largest.

twinkl.com

Three chillies

Measurement

Burning Up!

Measures

Measure, compare, add and subtract: lengths (m/cm); mass (kg/g); volume/capacity (l/ml).

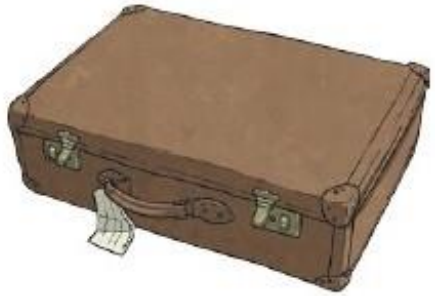

13kg 400g

The weight limit for the suitcase is 12kg. What weight needs to be taken out?

twinkl.com

Three chillies

Measurement

Burning Up!

Measures

Measure, compare, add and subtract: lengths (m/cm); mass (kg/g); volume/capacity (l/ml).

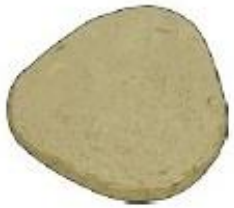

136g

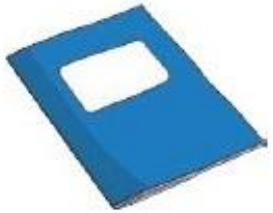

74g

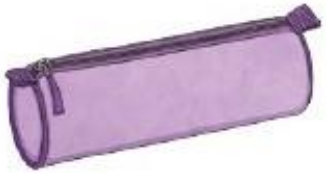

263g

What is the total weight of the objects?

twinkl.com

Maths

LO: To choose the correct unit of measure

How did you find this lesson?
Colour a small traffic light at the end of your work.

Red = I didn’t understand
Yellow = I need a bit more practice
Green = Got it!

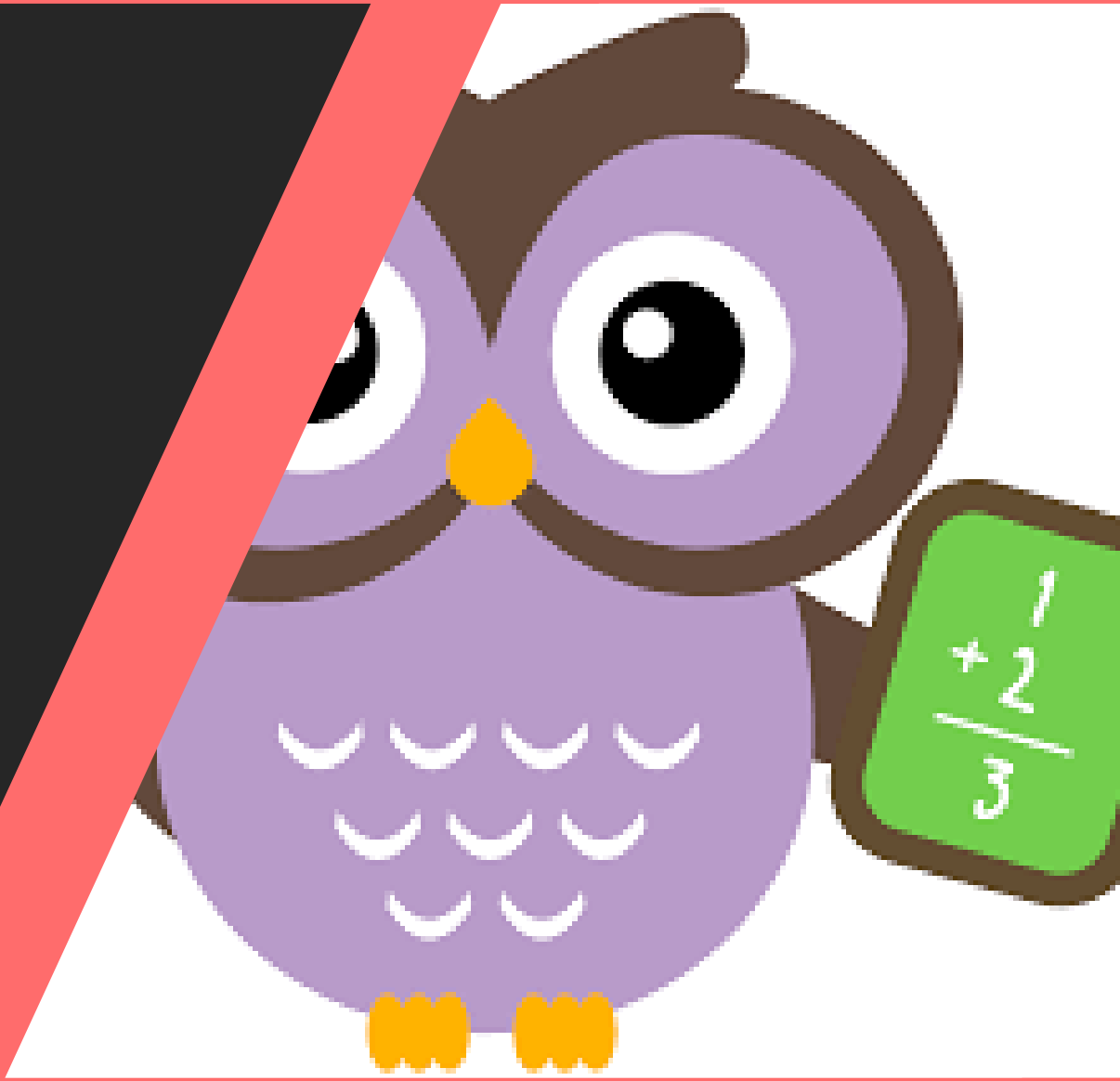

Science

LO: To make a healthy meal

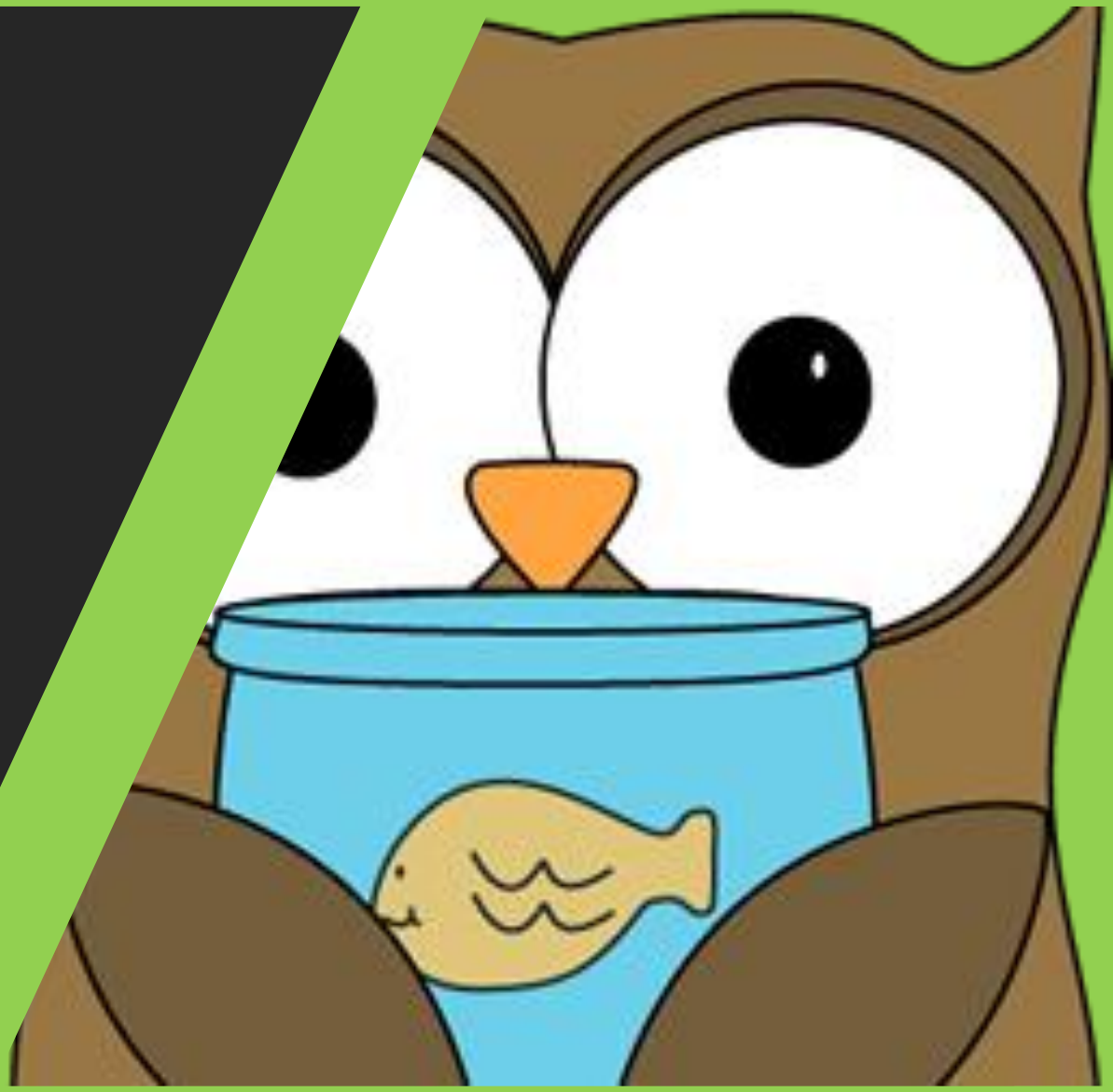

Do you remember what a “Healthy Plate” looks like?

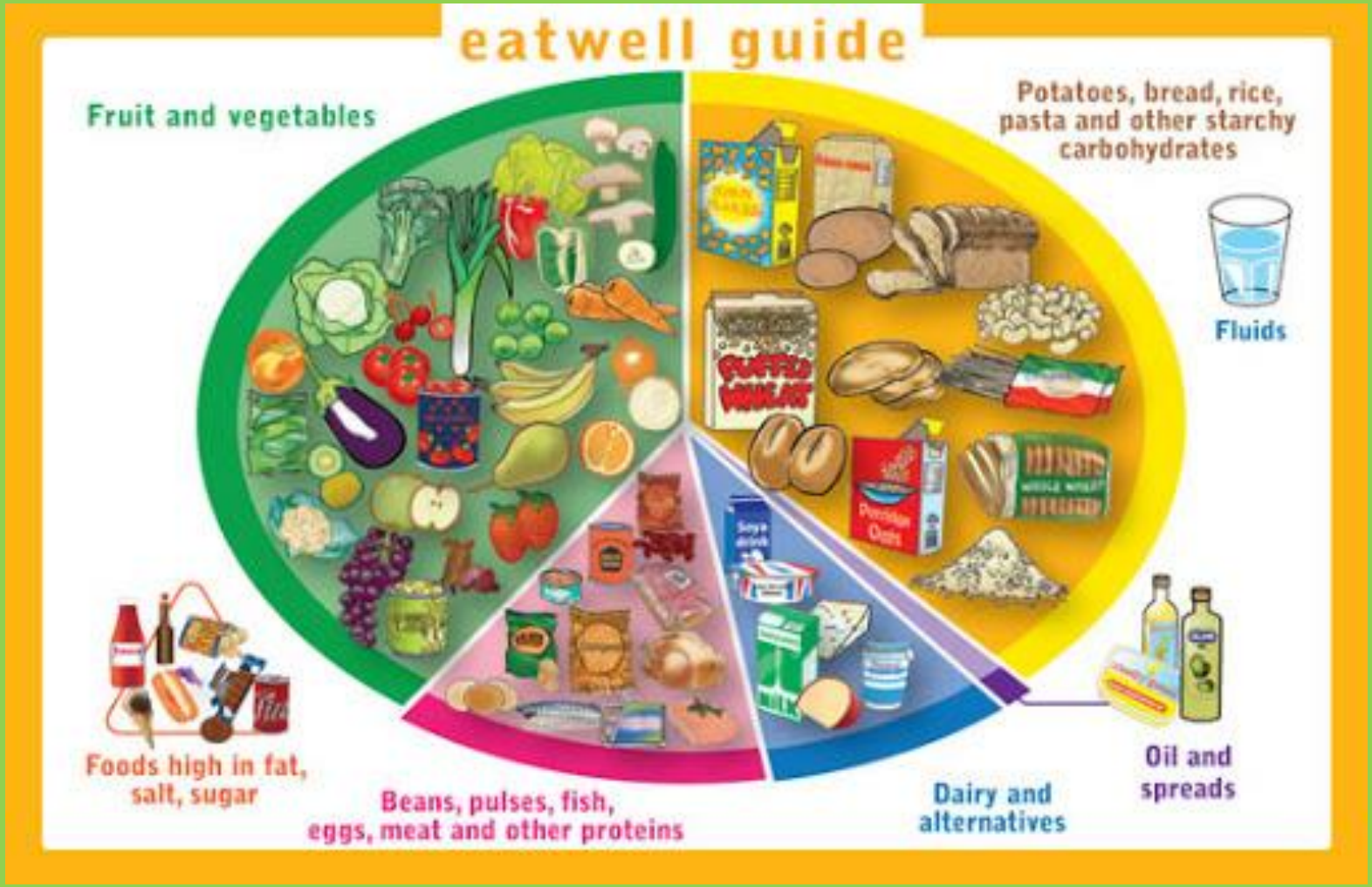

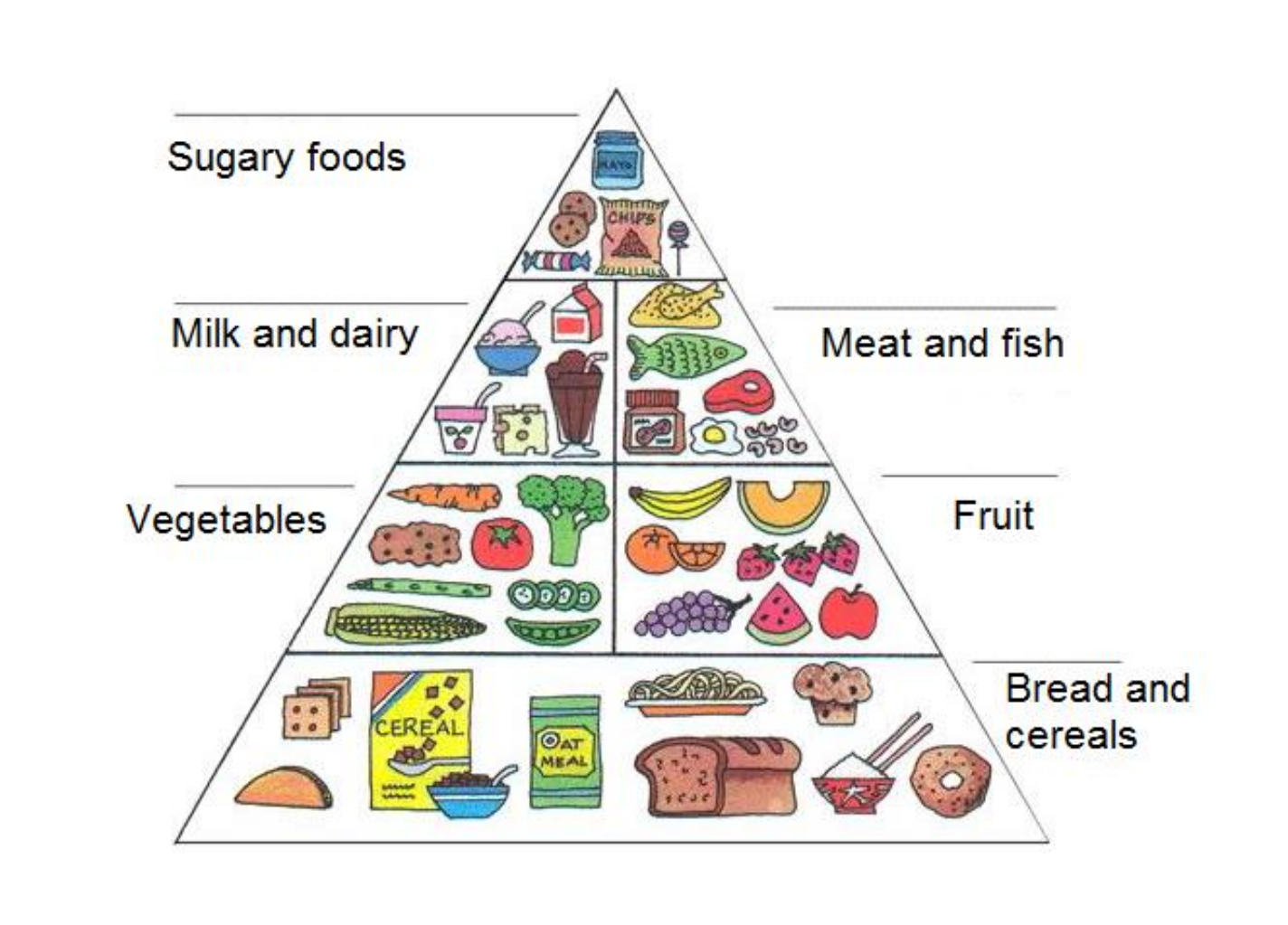

A food pyramid tells us which foods we should eat lots of, and which foods we should only have occasionally:

Book Task:

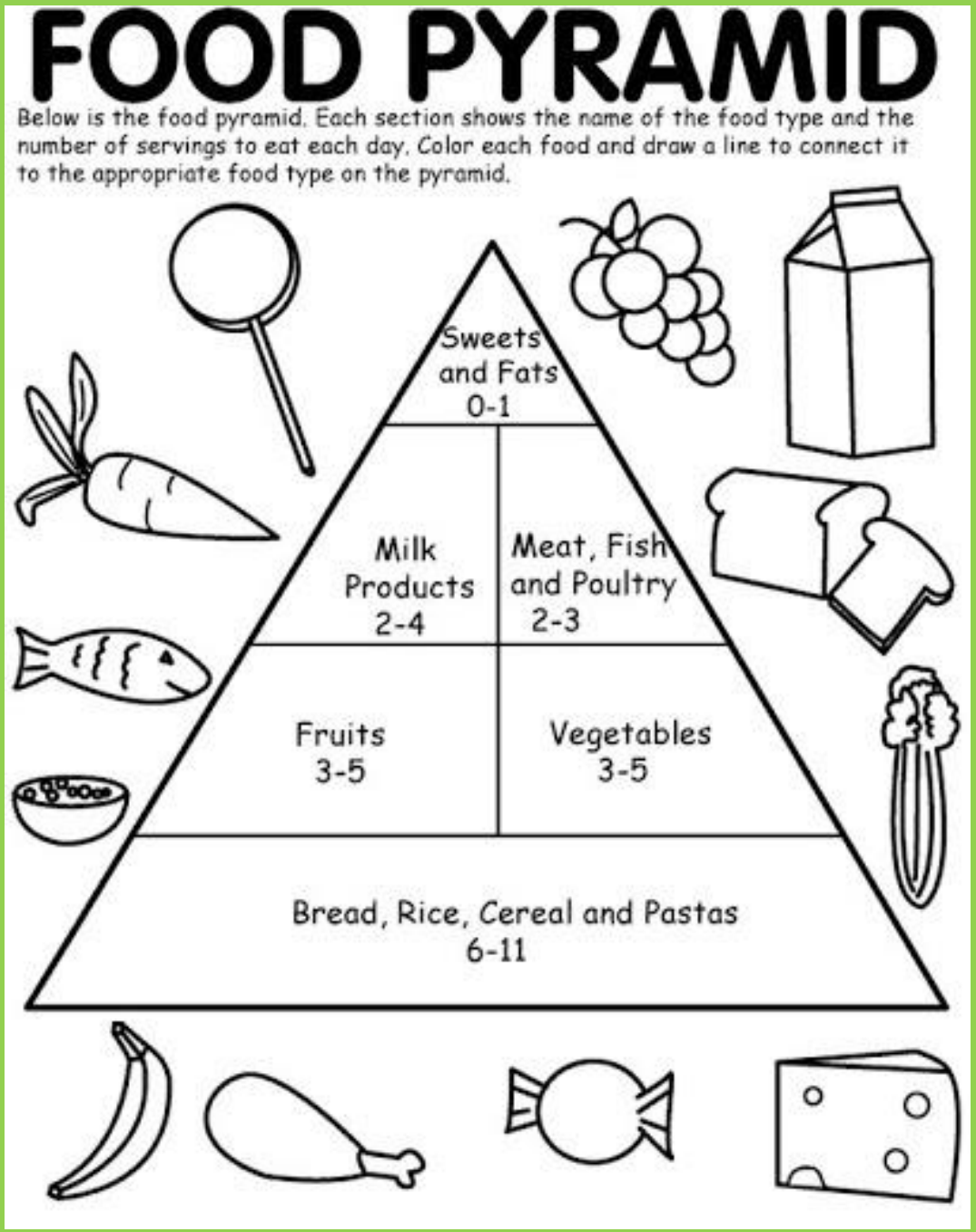

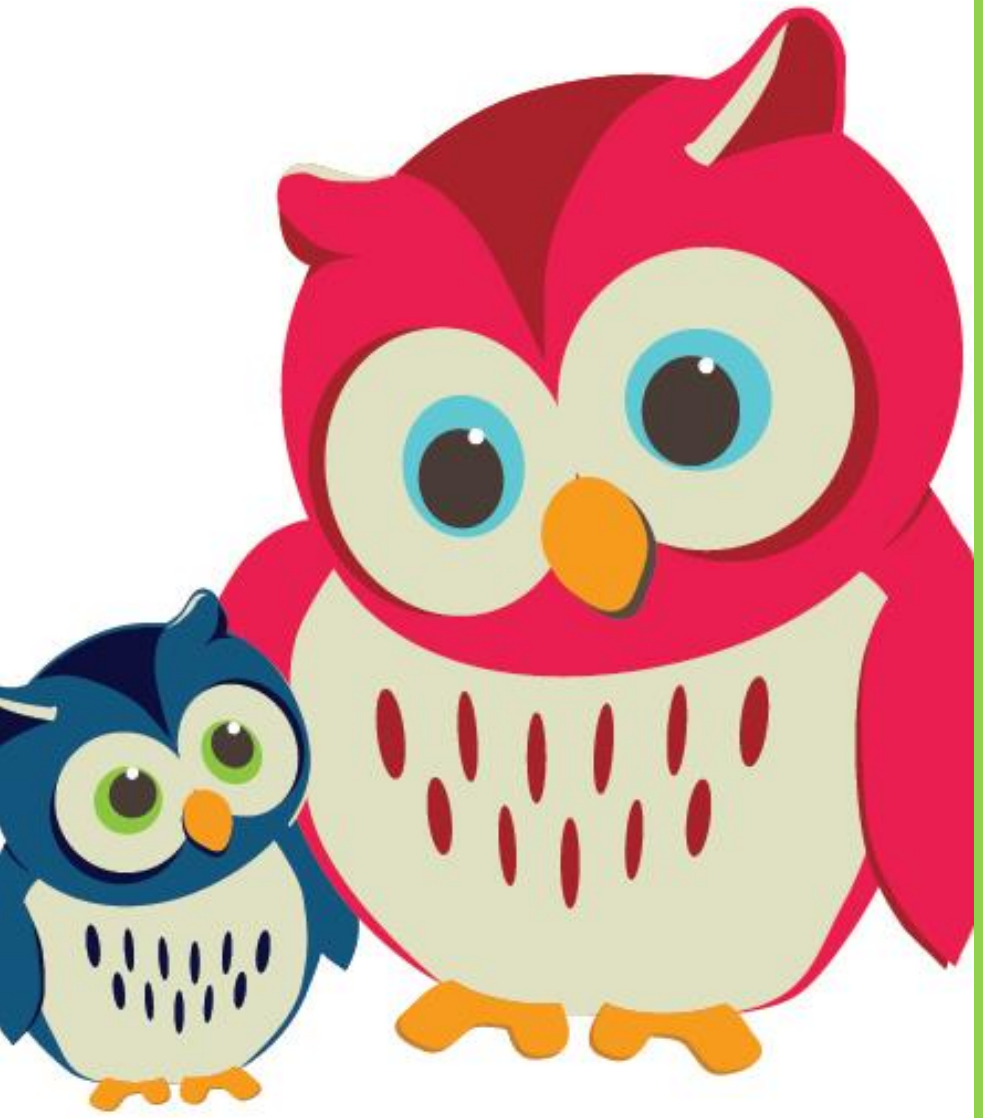

Where do these foods belong on the food pyramid?

Print this slide.

Draw labels to the correct section. Colour the foods!

Practical task!

- Help a grown-up to make one of your meals today.
- Which food groups does it contain? Could it be made healthier?
- Don’t forget! It’s important to wash your hands with soap and water before you prepare or eat your meal!

Optional extra task

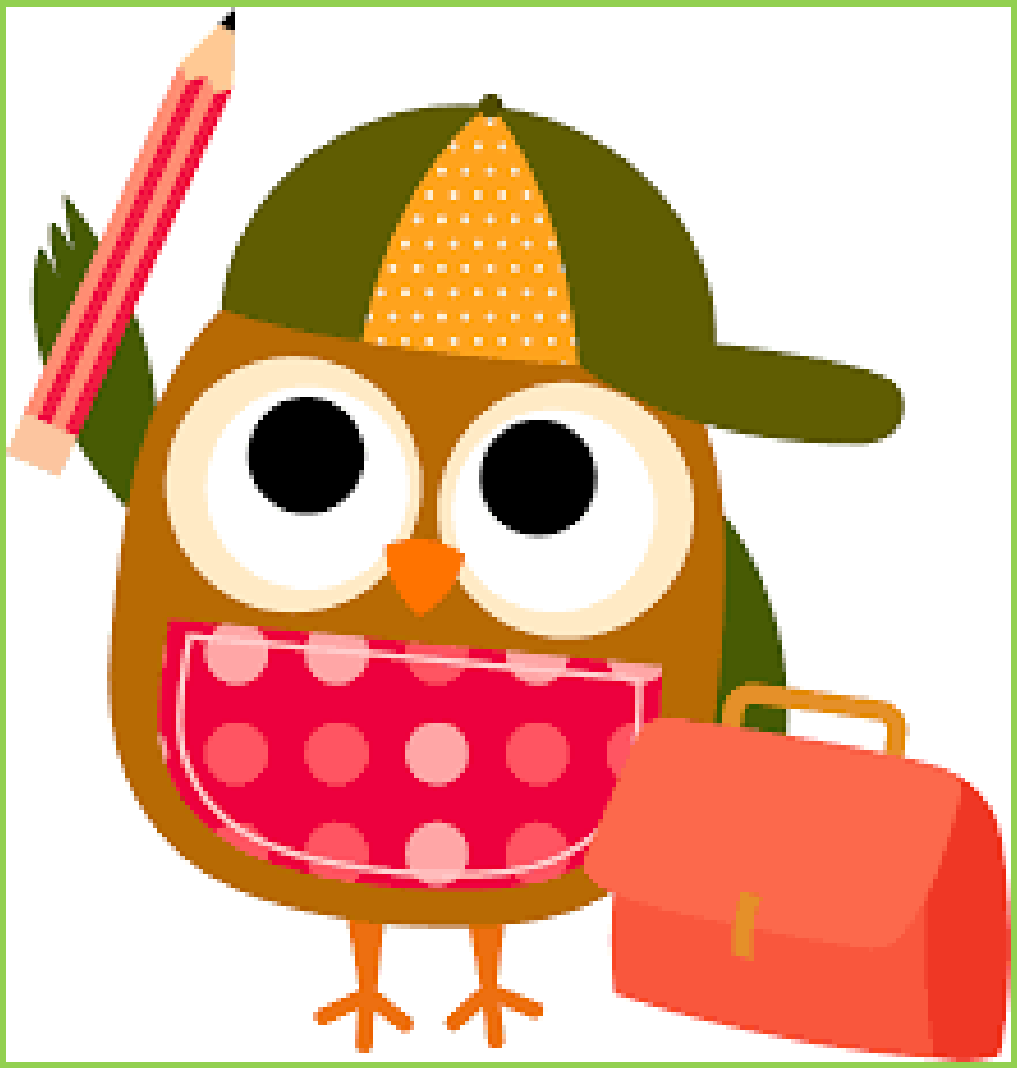

- Write a set of instructions explaining how to make the meal you prepared.
- Don’t forget to include all of the features of instructions we have been learning about!

- Bossy verbs, time conjunctions, prepositions, bullet points, sub-headings, commas.

Form II Home Learning 27/03/2020

Well done! You finished today's lessons!

I'm looking forward to seeing you all back at school soon!

Miss Ardley

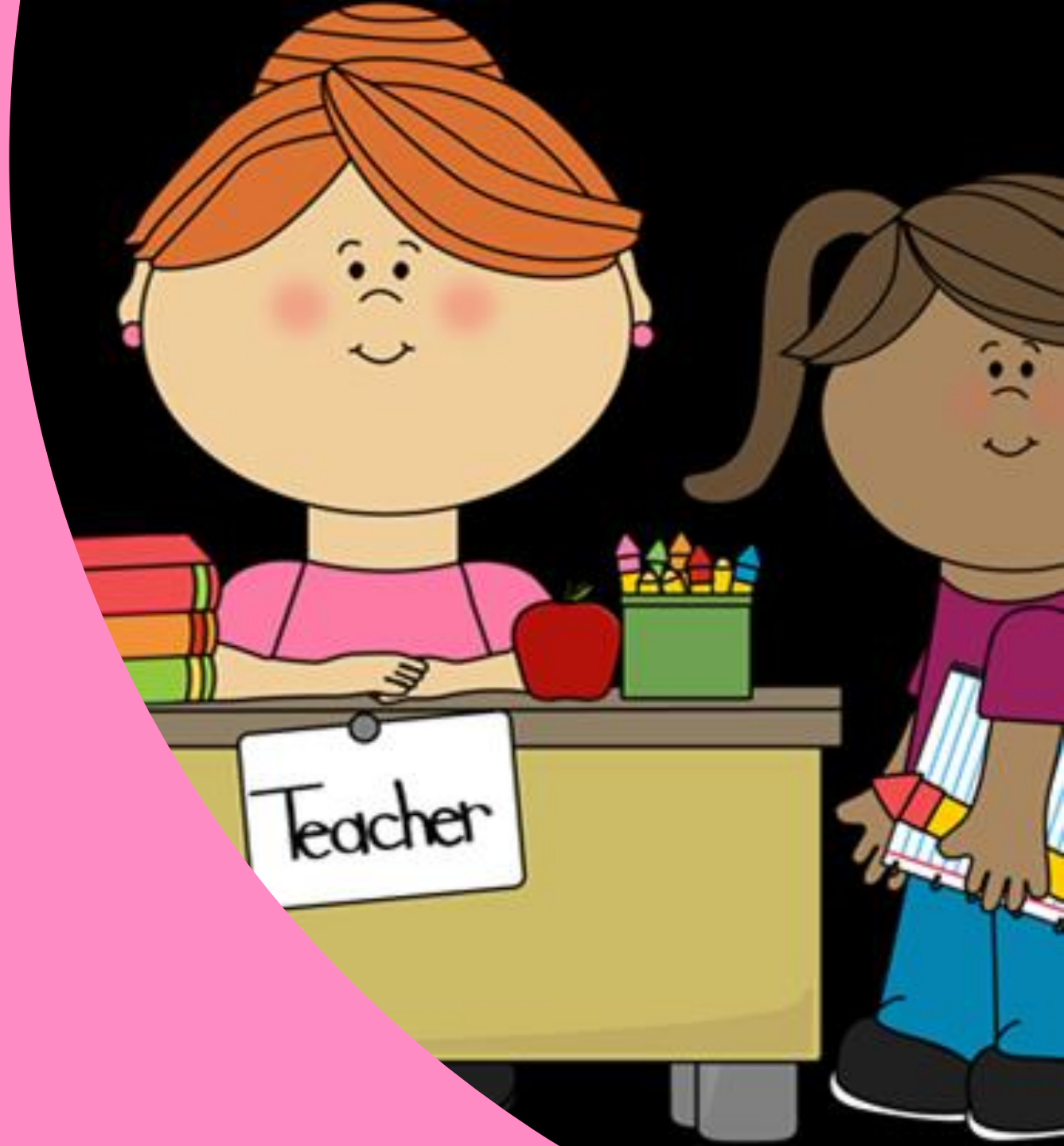